# Determining Place Value with Blocks

Name:

**Solve each problem.**

**1)**

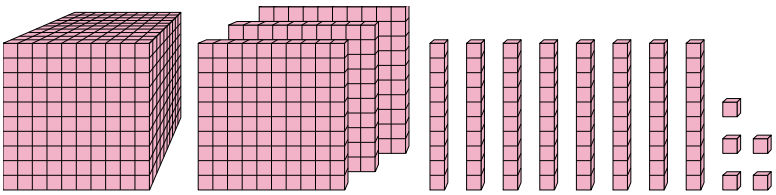

What digit is in the ones place in the number above?

**2)**

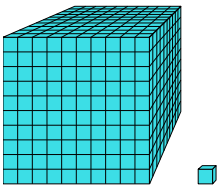

What digit is in the tens place in the number above?

**3)**

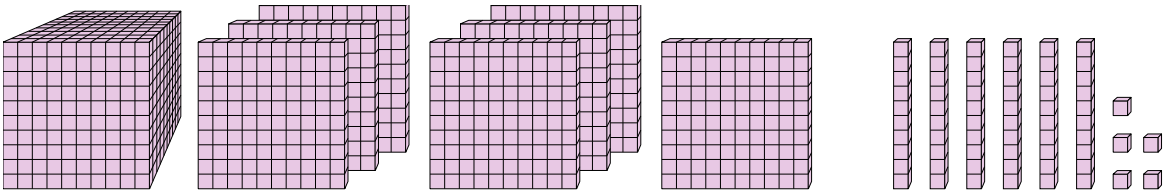

What digit is in the ones place in the number above?

**4)**

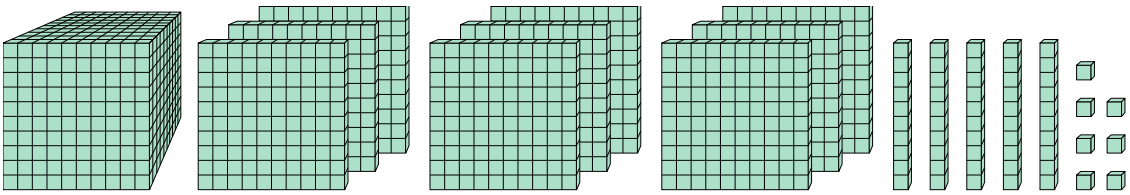

What digit is in the thousands place in the number above?

**5)**

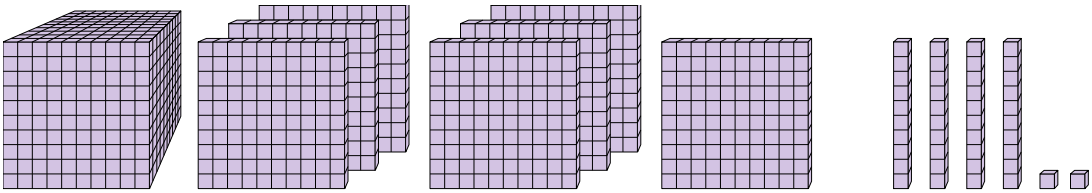

What digit is in the hundreds place in the number above?

**6)**

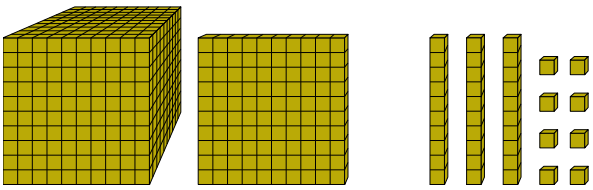

What digit is in the tens place in the number above?

**Answers**

1. _____
2. _____
3. _____
4. _____
5. _____
6. _____



| 1-6 | 83 | 67 | 50 | 33 | 17 | 0 |
|---|---|---|---|---|---|---|

Determining Place Value with Blocks

Name: **Answer Key**

**Solve each problem.**

**1)**

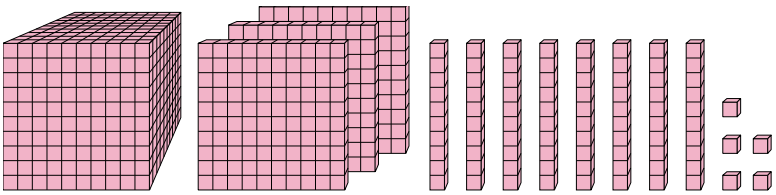

What digit is in the ones place in the number above?

**2)**

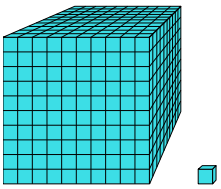

What digit is in the tens place in the number above?

**3)**

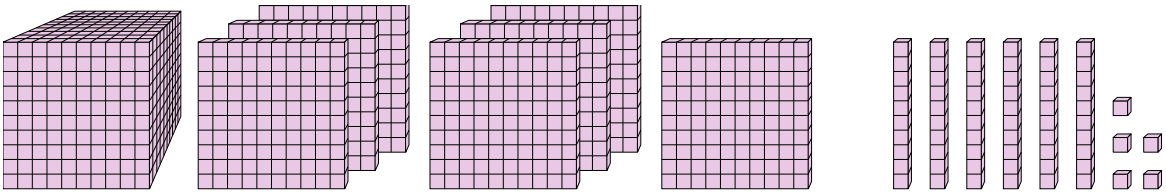

What digit is in the ones place in the number above?

**4)**

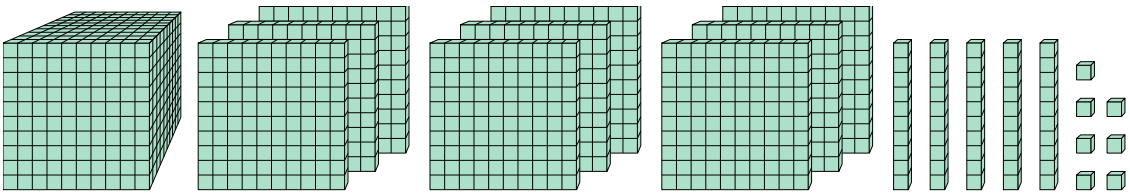

What digit is in the thousands place in the number above?

**5)**

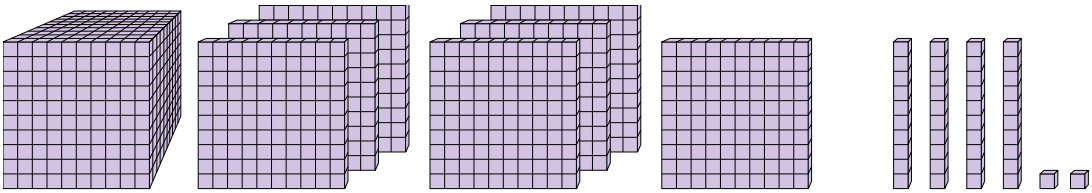

What digit is in the hundreds place in the number above?

**6)**

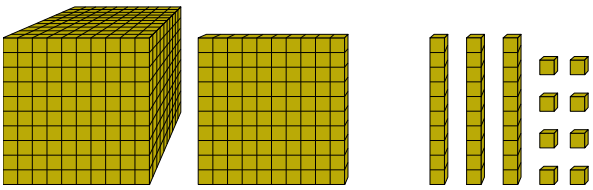

What digit is in the tens place in the number above?

**Answers**

1. 5
2. 0
3. 5
4. 1
5. 7
6. 3



| 1-6 | 83 | 67 | 50 | 33 | 17 | 0 |
|---|---|---|---|---|---|---|

# Determining Place Value with Blocks

Name:

**Solve each problem.**

**1)**

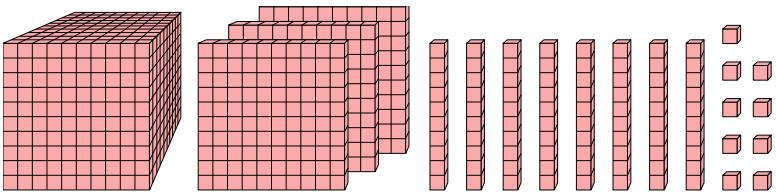

What digit is in the ones place in the number above?

**2)**

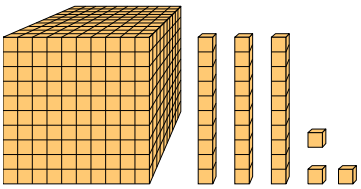

What digit is in the thousands place in the number above?

**3)**

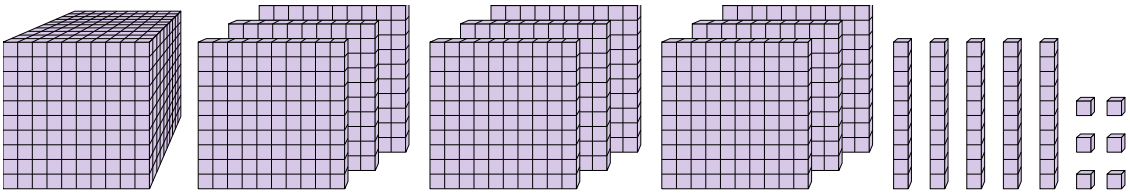

What digit is in the hundreds place in the number above?

**4)**

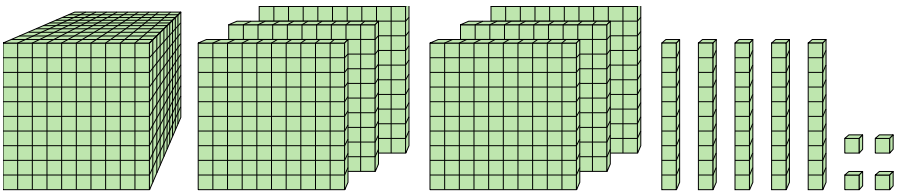

What digit is in the ones place in the number above?

**5)**

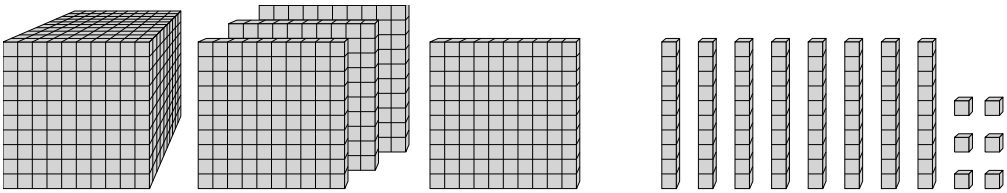

What digit is in the tens place in the number above?

**6)**

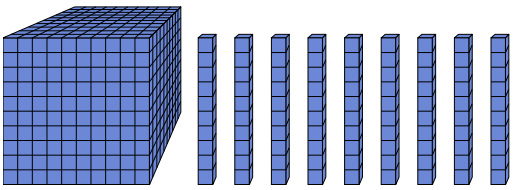

What digit is in the ones place in the number above?

**Answers**

1. _____
2. _____
3. _____
4. _____
5. _____
6. _____



| 1-6 | 83 | 67 | 50 | 33 | 17 | 0 |
|---|---|---|---|---|---|---|

Determining Place Value with Blocks

Name: **Answer Key**

**Solve each problem.**

**1)**

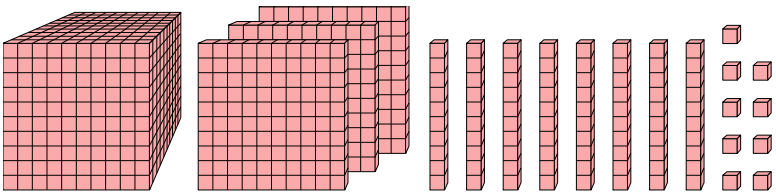

What digit is in the ones place in the number above?

**2)**

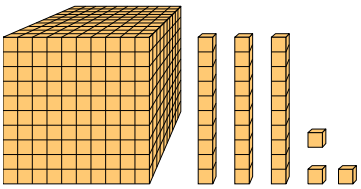

What digit is in the thousands place in the number above?

**3)**

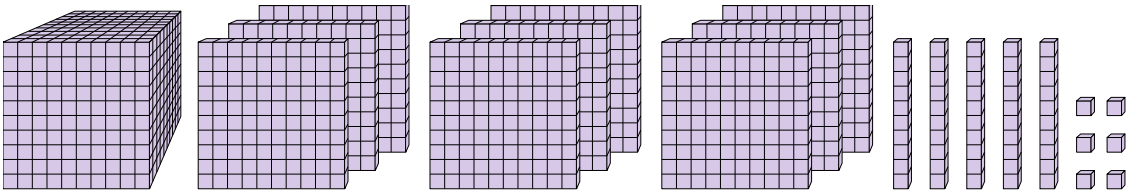

What digit is in the hundreds place in the number above?

**4)**

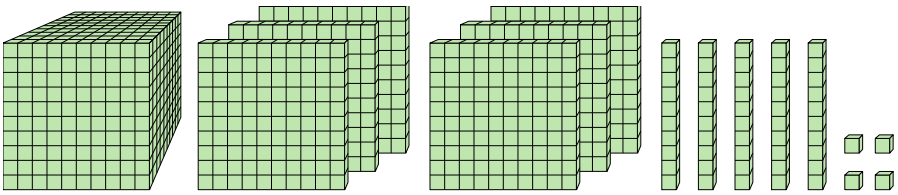

What digit is in the ones place in the number above?

**5)**

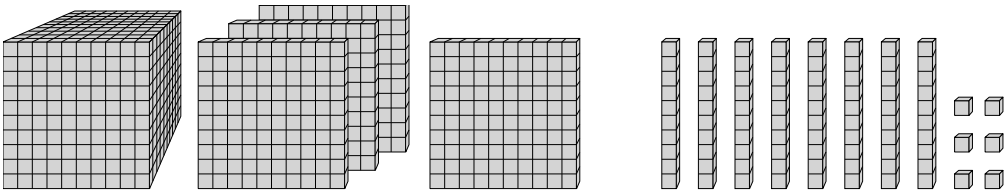

What digit is in the tens place in the number above?

**6)**

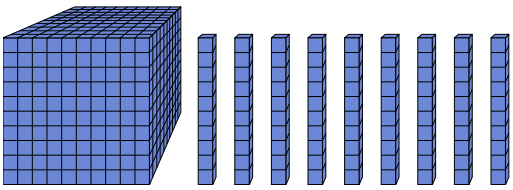

What digit is in the ones place in the number above?

**Answers**

1. 9
2. 1
3. 9
4. 4
5. 8
6. 0



| 1-6 | 83 | 67 | 50 | 33 | 17 | 0 |
|---|---|---|---|---|---|---|

# Determining Place Value with Blocks

Name:

**Solve each problem.**

**1)**

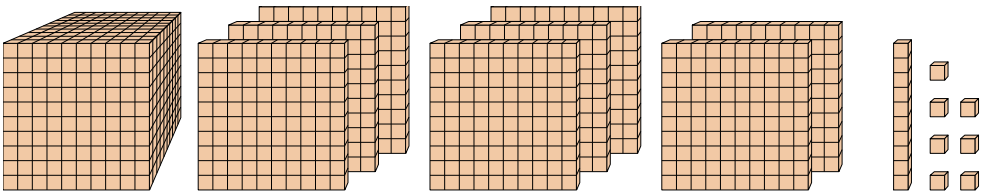

What digit is in the tens place in the number above?

**2)**

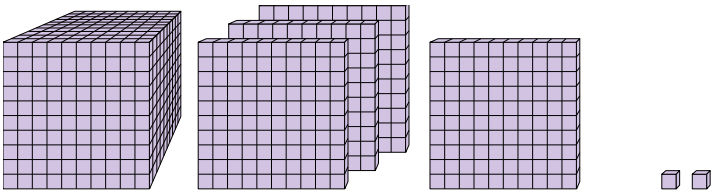

What digit is in the thousands place in the number above?

**3)**

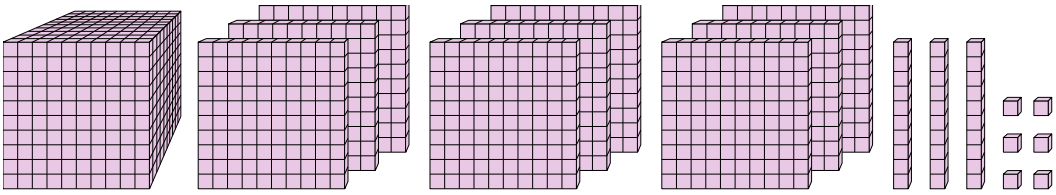

What digit is in the thousands place in the number above?

**4)**

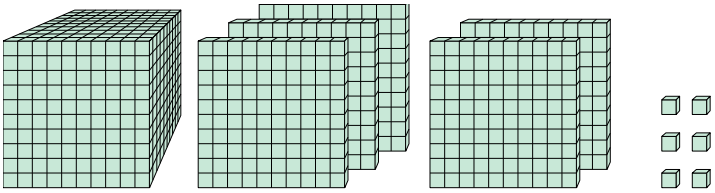

What digit is in the thousands place in the number above?

**5)**

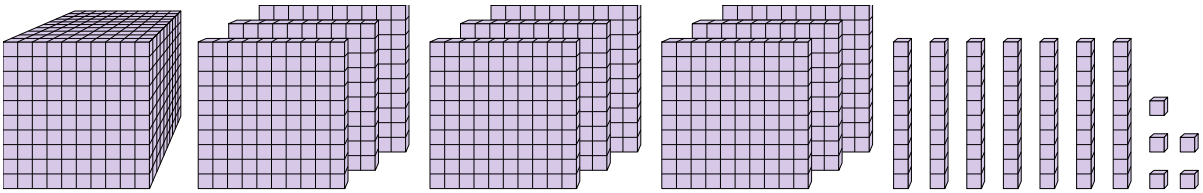

What digit is in the hundreds place in the number above?

**6)**

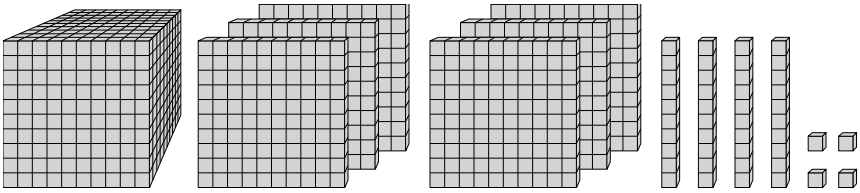

What digit is in the ones place in the number above?

**Answers**

1. _____
2. _____
3. _____
4. _____
5. _____
6. _____



| 1-6 | 83 | 67 | 50 | 33 | 17 | 0 |
|---|---|---|---|---|---|---|

Determining Place Value with Blocks

Name: **Answer Key**

**Solve each problem.**

**1)**

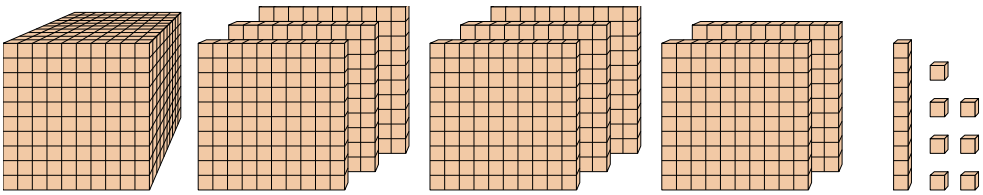

What digit is in the tens place in the number above?

**2)**

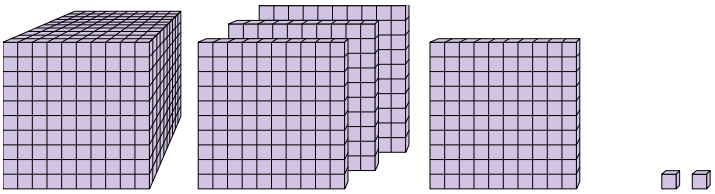

What digit is in the thousands place in the number above?

**3)**

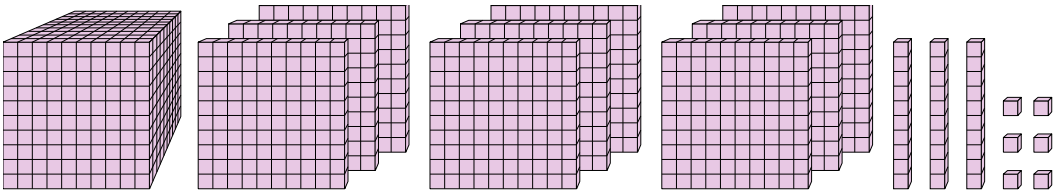

What digit is in the thousands place in the number above?

**4)**

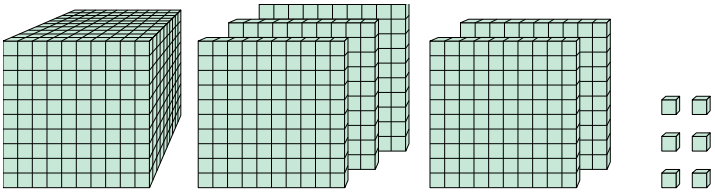

What digit is in the thousands place in the number above?

**5)**

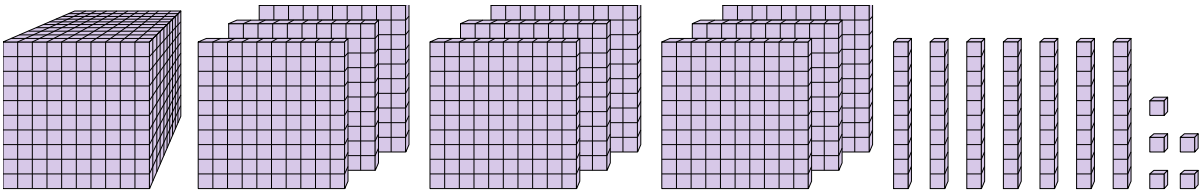

What digit is in the hundreds place in the number above?

**6)**

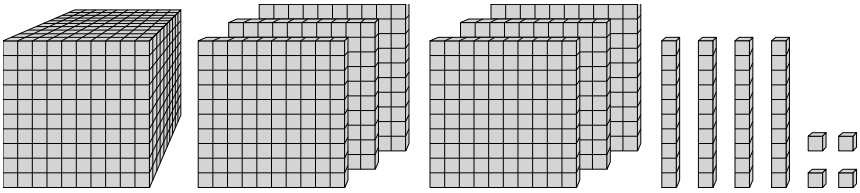

What digit is in the ones place in the number above?

**Answers**

1. 1
2. 1
3. 1
4. 1
5. 9
6. 4



| 1-6 | 83 | 67 | 50 | 33 | 17 | 0 |
|---|---|---|---|---|---|---|

# Determining Place Value with Blocks

Name:

**Solve each problem.**

**1)**

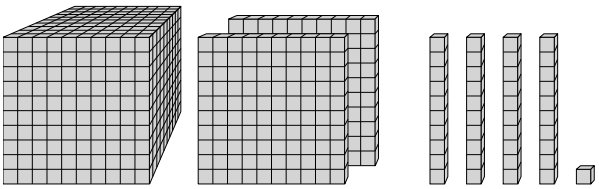

What digit is in the tens place in the number above?

**2)**

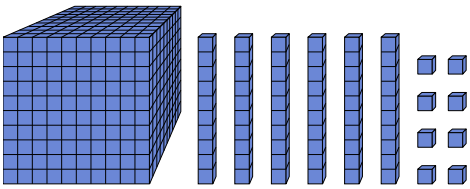

What digit is in the thousands place in the number above?

**3)**

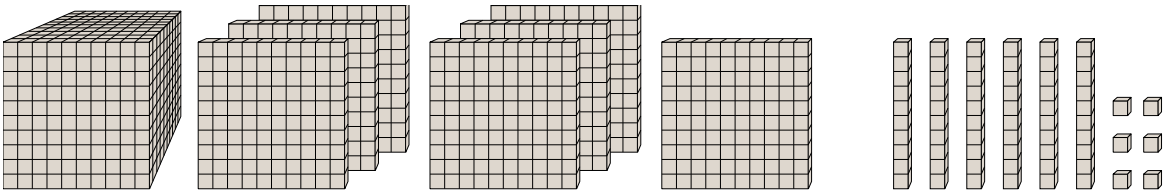

What digit is in the tens place in the number above?

**4)**

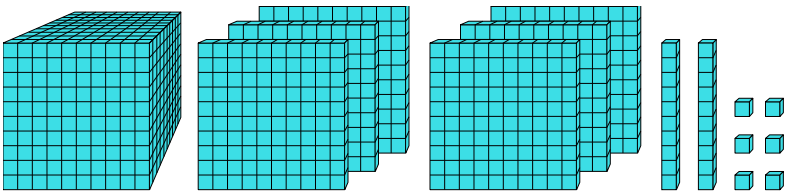

What digit is in the hundreds place in the number above?

**5)**

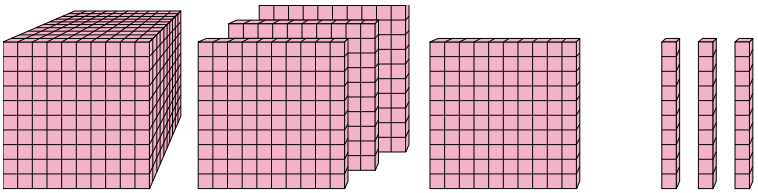

What digit is in the thousands place in the number above?

**6)**

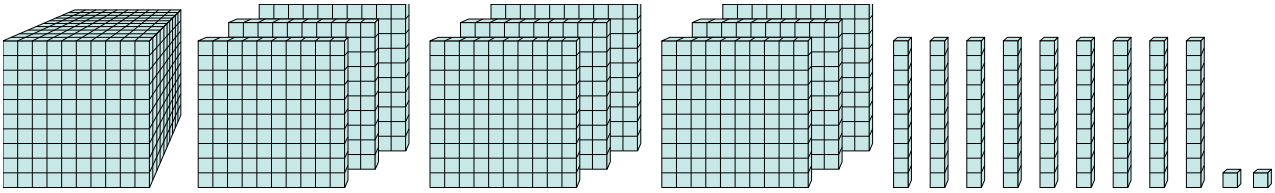

What digit is in the ones place in the number above?

**Answers**

1. _____
2. _____
3. _____
4. _____
5. _____
6. _____



| 1-6 | 83 | 67 | 50 | 33 | 17 | 0 |
|---|---|---|---|---|---|---|

Determining Place Value with Blocks

Name: **Answer Key**

**Solve each problem.**

**1)**

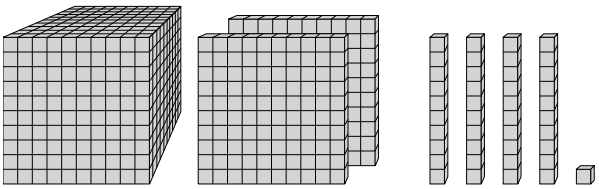

What digit is in the tens place in the number above?

**2)**

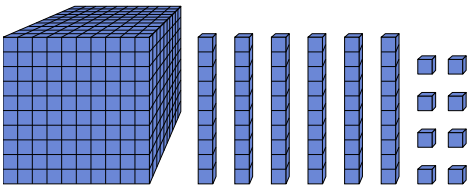

What digit is in the thousands place in the number above?

**3)**

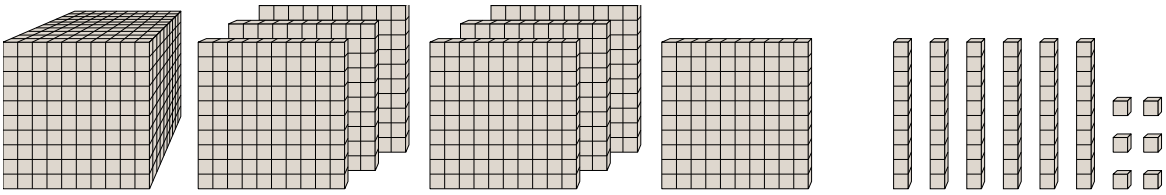

What digit is in the tens place in the number above?

**4)**

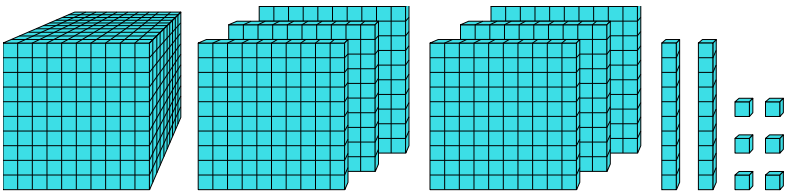

What digit is in the hundreds place in the number above?

**5)**

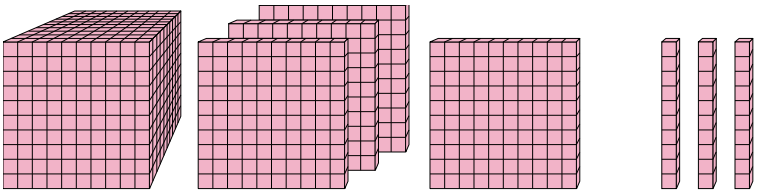

What digit is in the thousands place in the number above?

**6)**

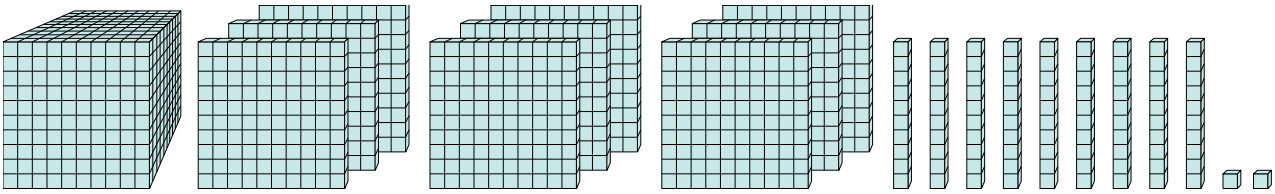

What digit is in the ones place in the number above?

**Answers**

1. 4
2. 1
3. 6
4. 6
5. 1
6. 2



| 1-6 | 83 | 67 | 50 | 33 | 17 | 0 |
|---|---|---|---|---|---|---|

Determining Place Value with Blocks Name:

**Solve each problem.**

**1)**

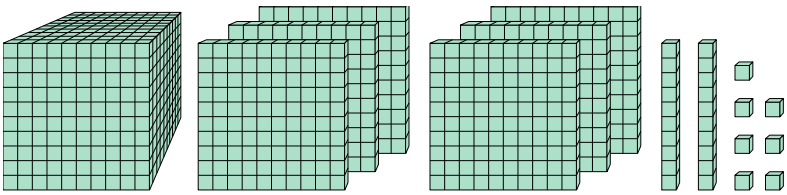

What digit is in the hundreds place in the number above?

**2)**

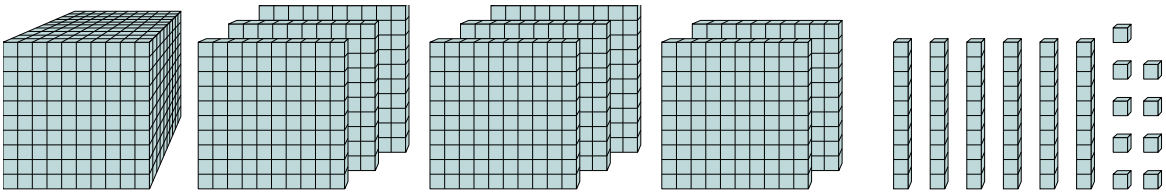

What digit is in the tens place in the number above?

**3)**

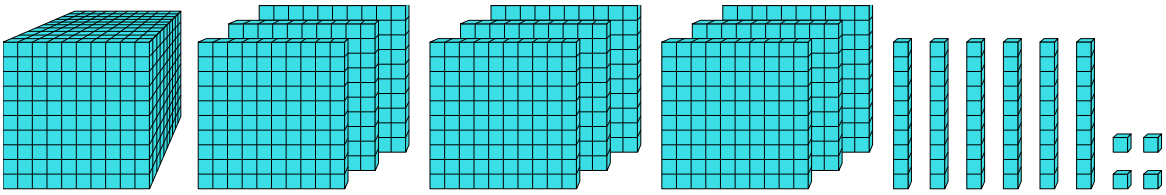

What digit is in the ones place in the number above?

**4)**

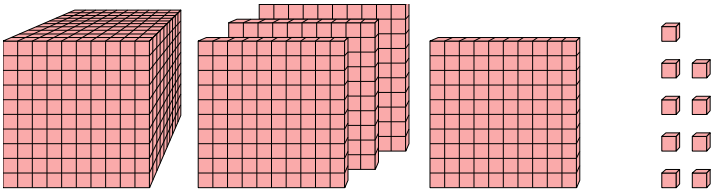

What digit is in the ones place in the number above?

**5)**

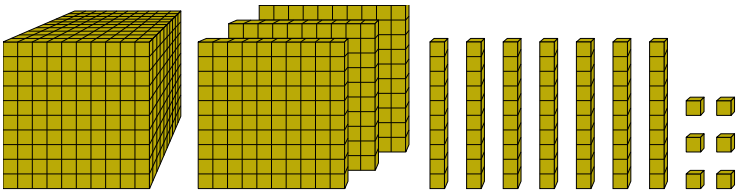

What digit is in the ones place in the number above?

**6)**

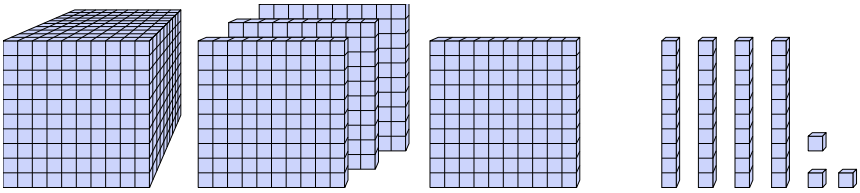

What digit is in the thousands place in the number above?

**Answers**

1. _____
2. _____
3. _____
4. _____
5. _____
6. _____



| 1-6 | 83 | 67 | 50 | 33 | 17 | 0 |
|---|---|---|---|---|---|---|

Determining Place Value with Blocks

Name: **Answer Key**

**Solve each problem.**

**1)**

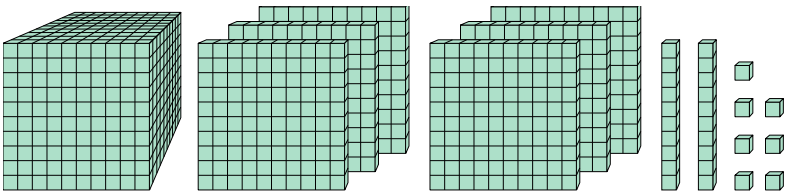

What digit is in the hundreds place in the number above?

**2)**

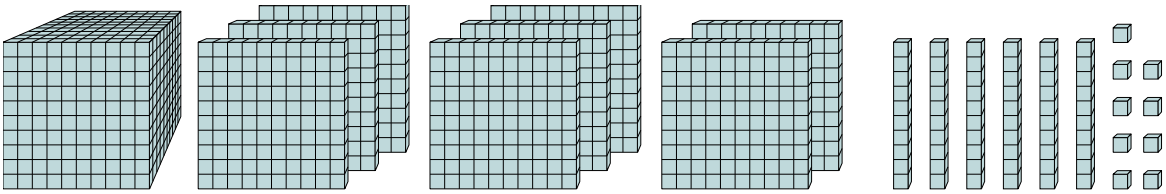

What digit is in the tens place in the number above?

**3)**

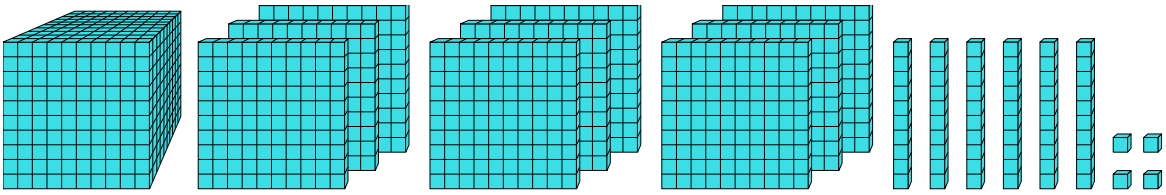

What digit is in the ones place in the number above?

**4)**

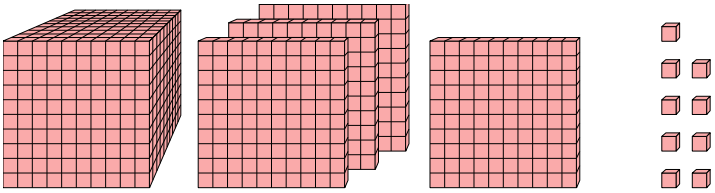

What digit is in the ones place in the number above?

**5)**

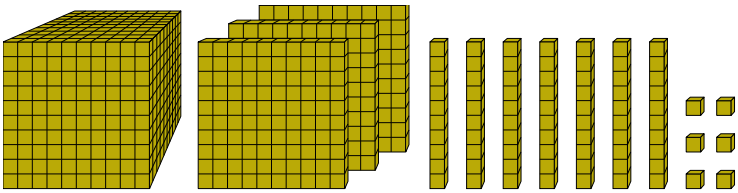

What digit is in the ones place in the number above?

**6)**

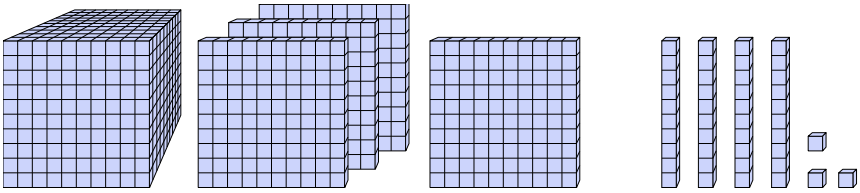

What digit is in the thousands place in the number above?

**Answers**

1. 6
2. 6
3. 4
4. 9
5. 6
6. 1



| 1-6 | 83 | 67 | 50 | 33 | 17 | 0 |
|---|---|---|---|---|---|---|

# Determining Place Value with Blocks

Name:

**Solve each problem.**

**1)**

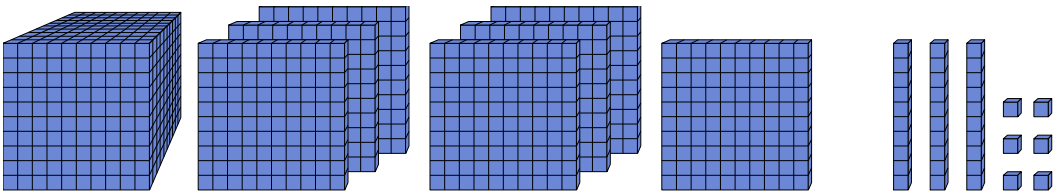

What digit is in the ones place in the number above?

**2)**

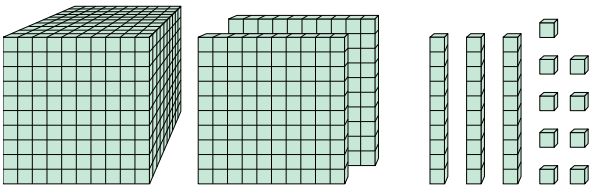

What digit is in the tens place in the number above?

**3)**

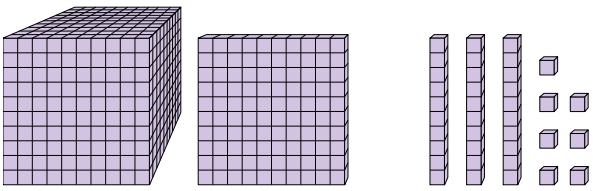

What digit is in the hundreds place in the number above?

**4)**

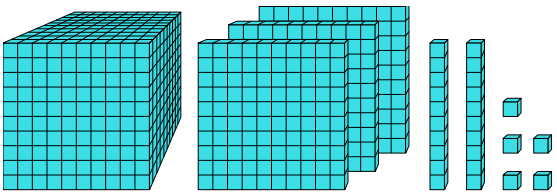

What digit is in the hundreds place in the number above?

**5)**

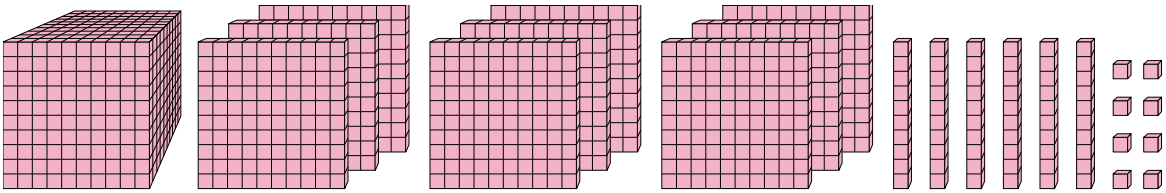

What digit is in the hundreds place in the number above?

**6)**

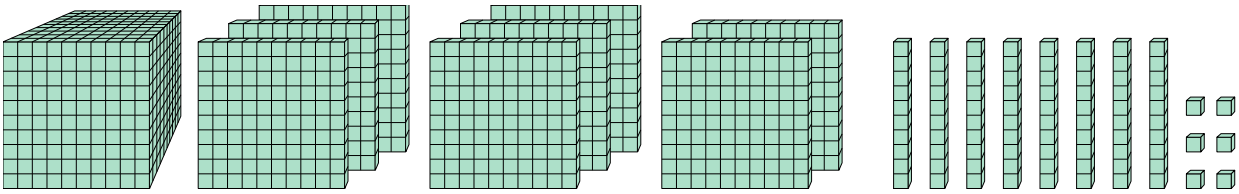

What digit is in the thousands place in the number above?

**Answers**

1. _____
2. _____
3. _____
4. _____
5. _____
6. _____



| 1-6 | 83 | 67 | 50 | 33 | 17 | 0 |
|---|---|---|---|---|---|---|

Determining Place Value with Blocks

Name: **Answer Key**

**Solve each problem.**

**1)**

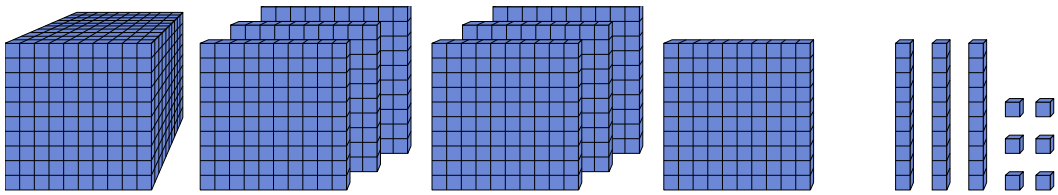

What digit is in the ones place in the number above?

**2)**

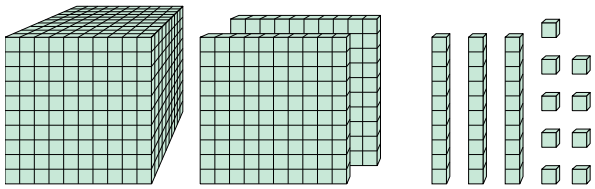

What digit is in the tens place in the number above?

**3)**

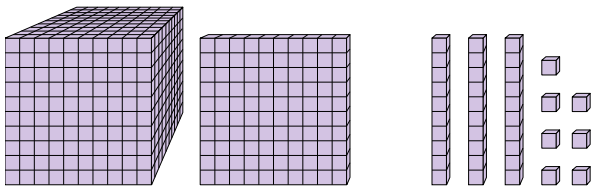

What digit is in the hundreds place in the number above?

**4)**

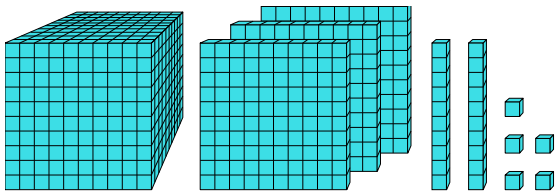

What digit is in the hundreds place in the number above?

**5)**

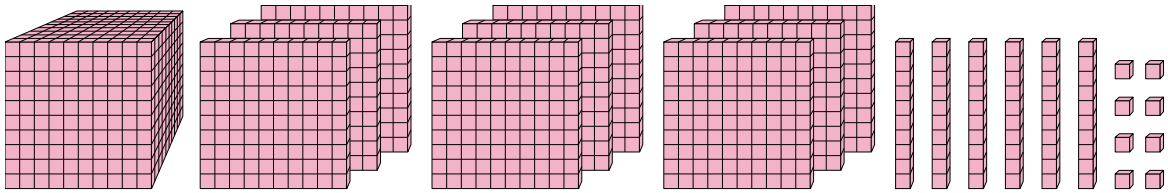

What digit is in the hundreds place in the number above?

**6)**

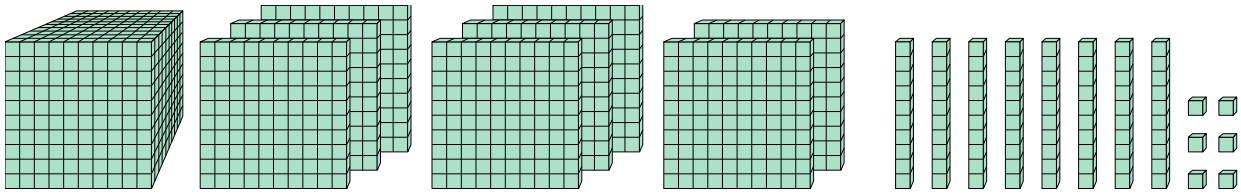

What digit is in the thousands place in the number above?

**Answers**

1. 6
2. 3
3. 1
4. 3
5. 9
6. 1



| 1-6 | 83 | 67 | 50 | 33 | 17 | 0 |
|---|---|---|---|---|---|---|

# Determining Place Value with Blocks

Name:

**Solve each problem.**

**1)**

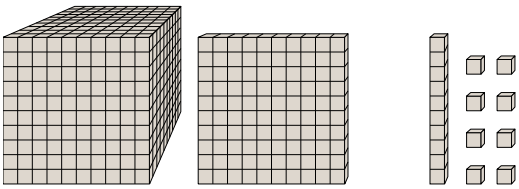

What digit is in the thousands place in the number above?

**2)**

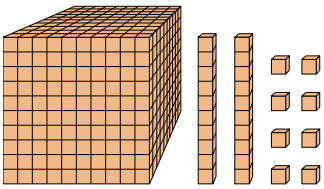

What digit is in the hundreds place in the number above?

**3)**

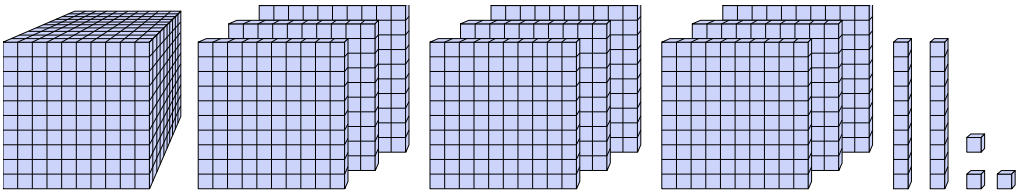

What digit is in the tens place in the number above?

**4)**

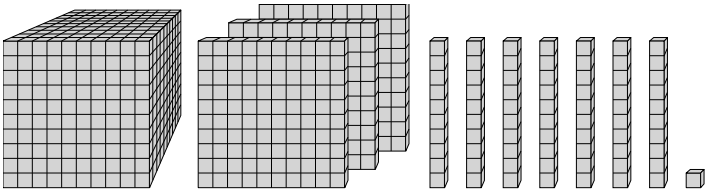

What digit is in the ones place in the number above?

**5)**

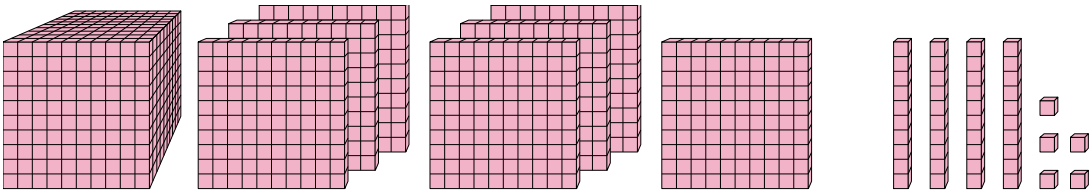

What digit is in the thousands place in the number above?

**6)**

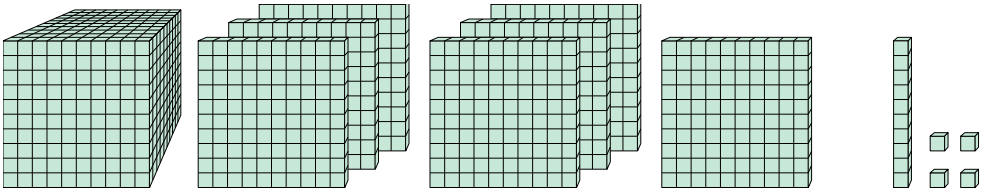

What digit is in the hundreds place in the number above?

**Answers**

1. _____
2. _____
3. _____
4. _____
5. _____
6. _____



| 1-6 | 83 | 67 | 50 | 33 | 17 | 0 |
|---|---|---|---|---|---|---|

Determining Place Value with Blocks

Name: **Answer Key**

**Solve each problem.**

**1)**

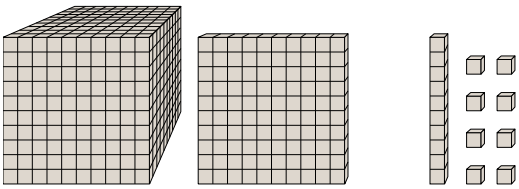

What digit is in the thousands place in the number above?

**2)**

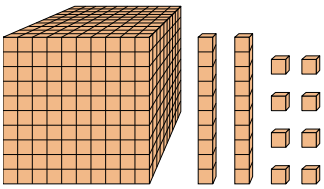

What digit is in the hundreds place in the number above?

**3)**

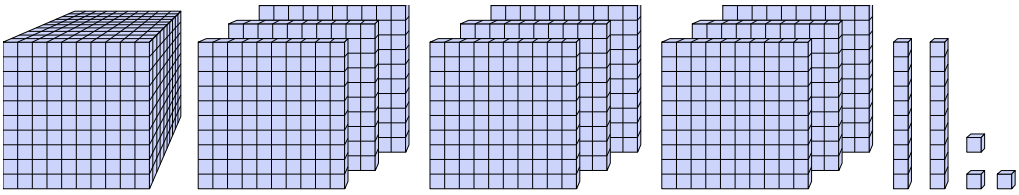

What digit is in the tens place in the number above?

**4)**

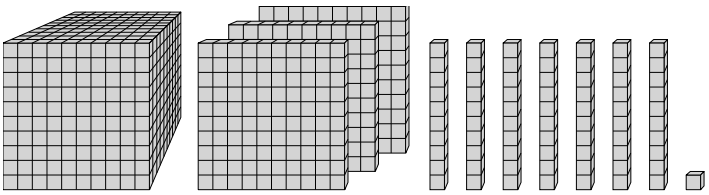

What digit is in the ones place in the number above?

**5)**

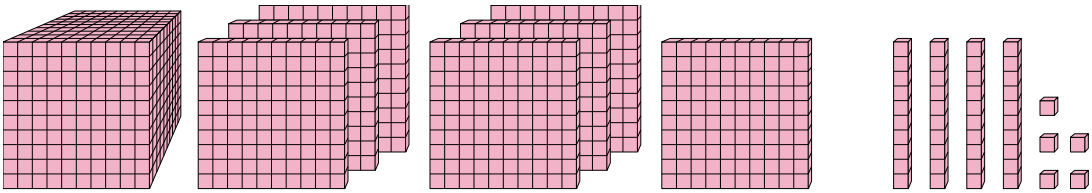

What digit is in the thousands place in the number above?

**6)**

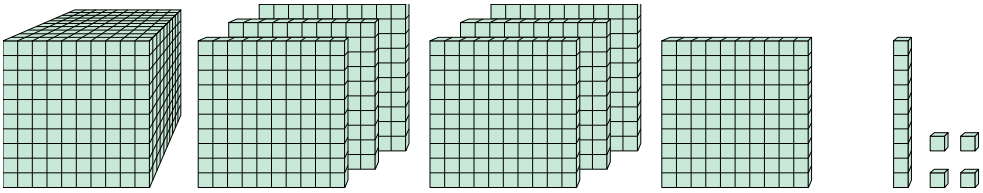

What digit is in the hundreds place in the number above?

**Answers**

1. **1**
2. **0**
3. **2**
4. **1**
5. **1**
6. **7**

Determining Place Value with Blocks Name:

**Solve each problem.**

**1)**

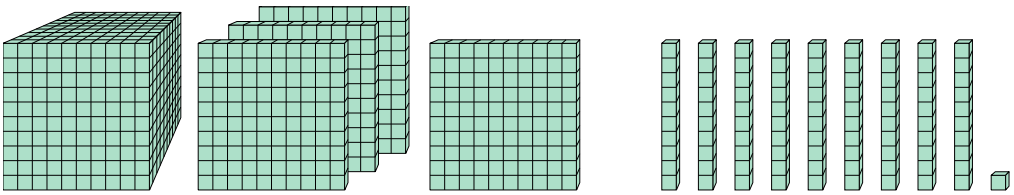

What digit is in the hundreds place in the number above?

**2)**

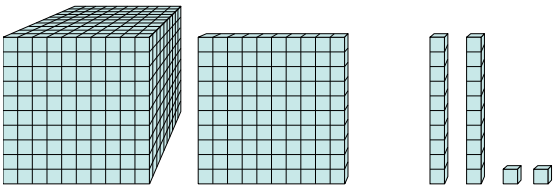

What digit is in the hundreds place in the number above?

**3)**

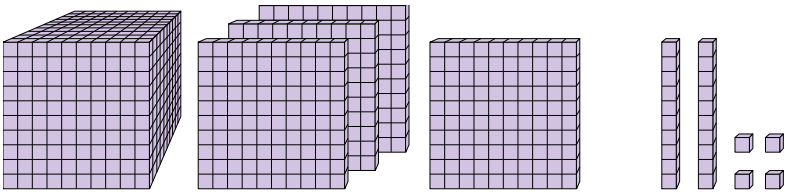

What digit is in the ones place in the number above?

**4)**

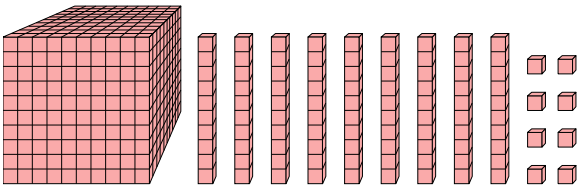

What digit is in the thousands place in the number above?

**5)**

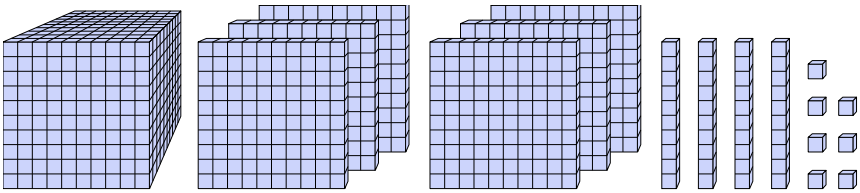

What digit is in the hundreds place in the number above?

**6)**

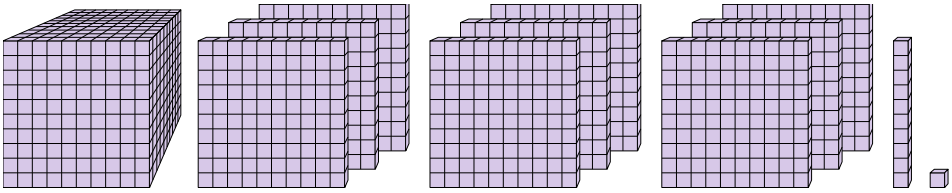

What digit is in the tens place in the number above?

**Answers**

1. _____
2. _____
3. _____
4. _____
5. _____
6. _____



| 1-6 | 83 | 67 | 50 | 33 | 17 | 0 |
|---|---|---|---|---|---|---|

Determining Place Value with Blocks

Name: **Answer Key**

**Solve each problem.**

**1)**

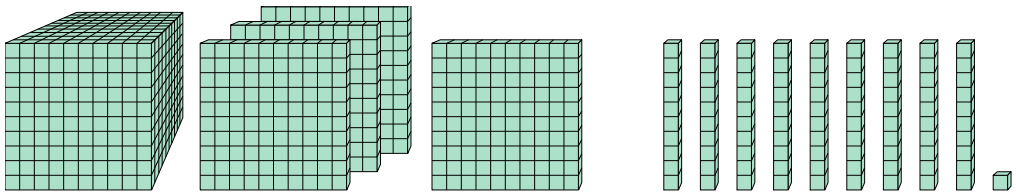

What digit is in the hundreds place in the number above?

**2)**

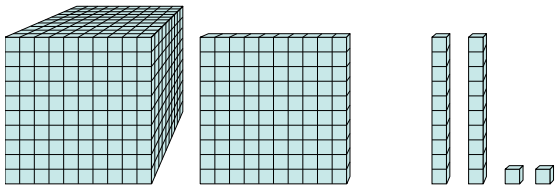

What digit is in the hundreds place in the number above?

**3)**

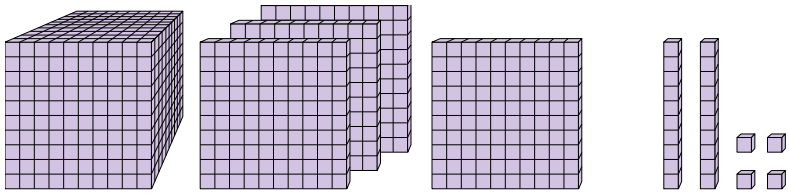

What digit is in the ones place in the number above?

**4)**

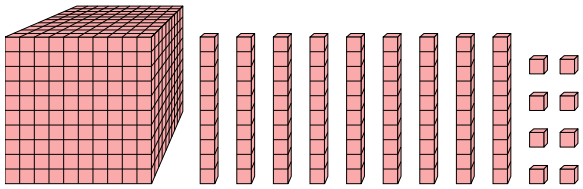

What digit is in the thousands place in the number above?

**5)**

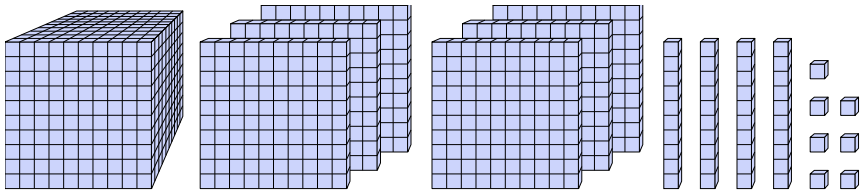

What digit is in the hundreds place in the number above?

**6)**

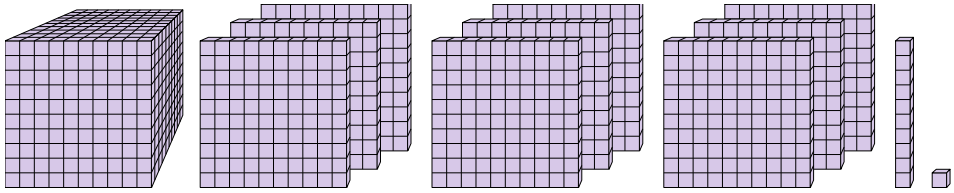

What digit is in the tens place in the number above?

**Answers**

1. 4
2. 1
3. 4
4. 1
5. 6
6. 1



| 1-6 | 83 | 67 | 50 | 33 | 17 | 0 |
|---|---|---|---|---|---|---|

Determining Place Value with Blocks Name:

**Solve each problem.**

**1)**

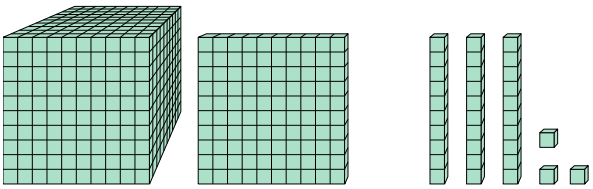

What digit is in the thousands place in the number above?

**2)**

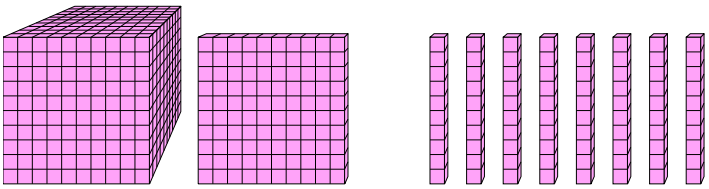

What digit is in the ones place in the number above?

**3)**

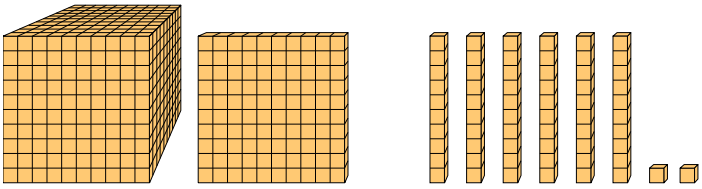

What digit is in the hundreds place in the number above?

**4)**

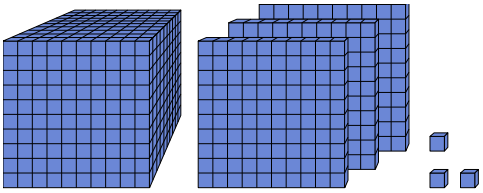

What digit is in the tens place in the number above?

**5)**

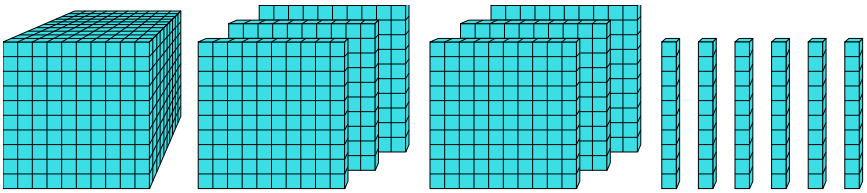

What digit is in the hundreds place in the number above?

**6)**

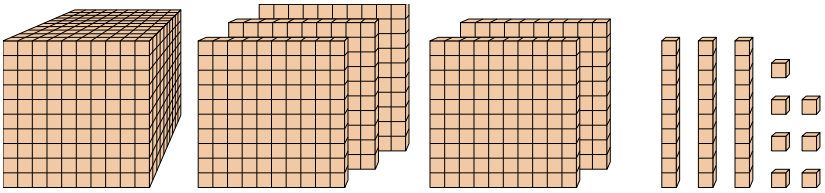

What digit is in the tens place in the number above?

**Answers**

1. _____
2. _____
3. _____
4. _____
5. _____
6. _____



| 1-6 | 83 | 67 | 50 | 33 | 17 | 0 |
|---|---|---|---|---|---|---|

Determining Place Value with Blocks

Name: **Answer Key**

**Solve each problem.**

**1)**

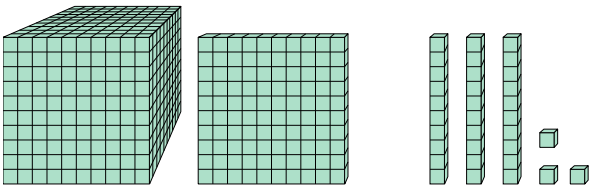

What digit is in the thousands place in the number above?

**2)**

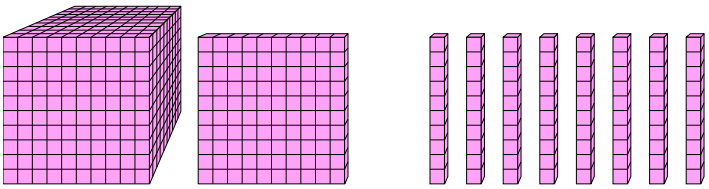

What digit is in the ones place in the number above?

**3)**

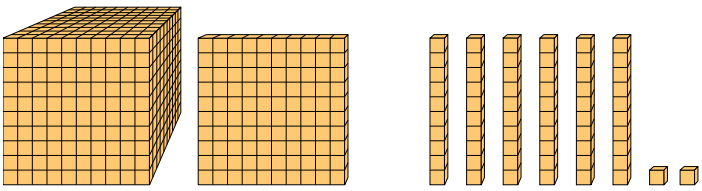

What digit is in the hundreds place in the number above?

**4)**

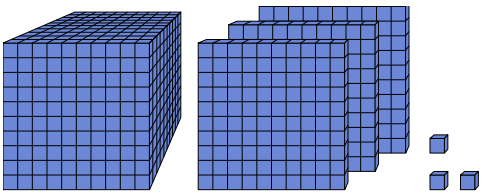

What digit is in the tens place in the number above?

**5)**

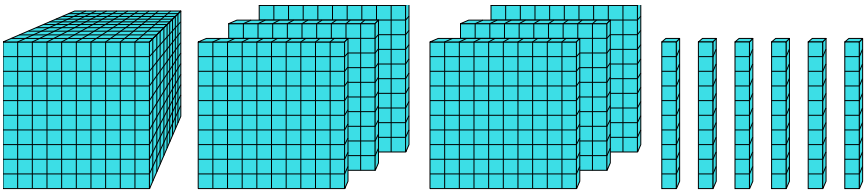

What digit is in the hundreds place in the number above?

**6)**

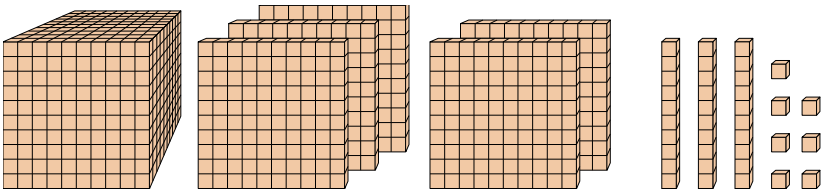

What digit is in the tens place in the number above?

**Answers**

1. **1**
2. **0**
3. **1**
4. **0**
5. **6**
6. **3**



| 1-6 | 83 | 67 | 50 | 33 | 17 | 0 |
|---|---|---|---|---|---|---|

Determining Place Value with Blocks Name:

**Solve each problem.**

**1)**

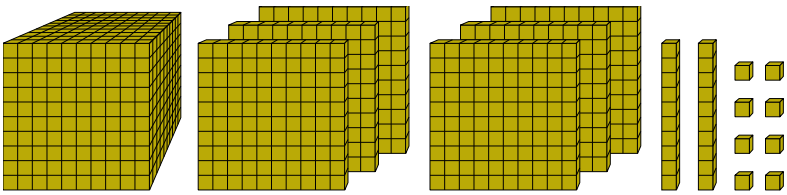

What digit is in the tens place in the number above?

**2)**

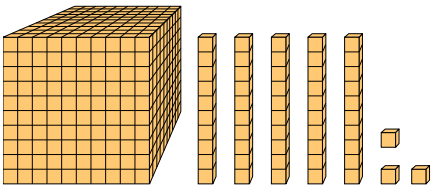

What digit is in the tens place in the number above?

**3)**

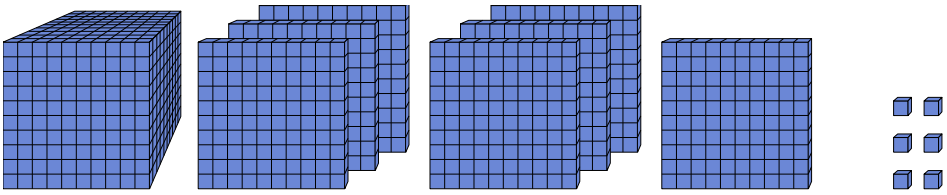

What digit is in the hundreds place in the number above?

**4)**

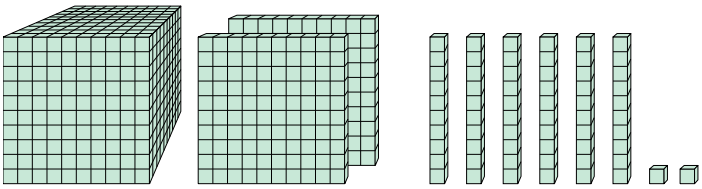

What digit is in the thousands place in the number above?

**5)**

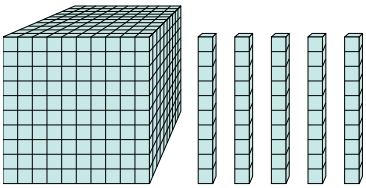

What digit is in the ones place in the number above?

**6)**

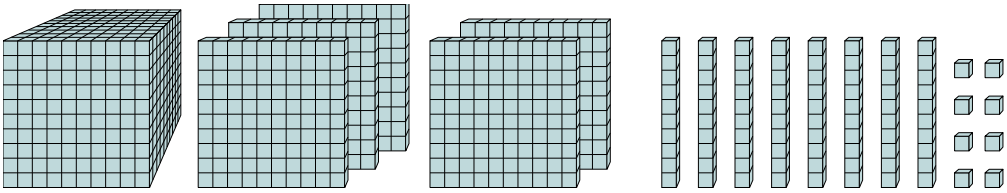

What digit is in the hundreds place in the number above?

**Answers**

1. _____
2. _____
3. _____
4. _____
5. _____
6. _____



| 1-6 | 83 | 67 | 50 | 33 | 17 | 0 |
|---|---|---|---|---|---|---|

Determining Place Value with Blocks

Name: **Answer Key**

**Solve each problem.**

**1)**

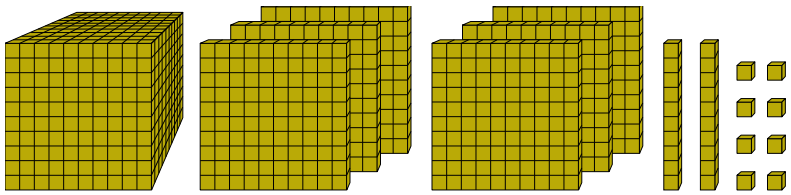

What digit is in the tens place in the number above?

**2)**

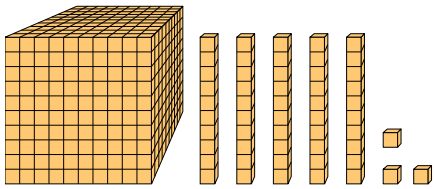

What digit is in the tens place in the number above?

**3)**

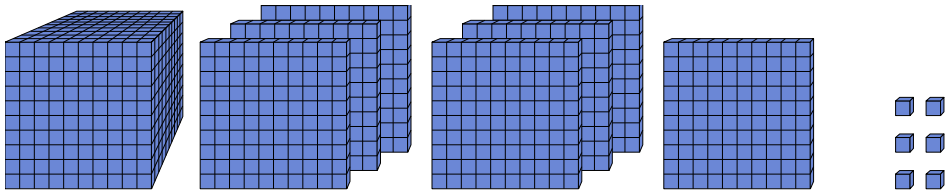

What digit is in the hundreds place in the number above?

**4)**

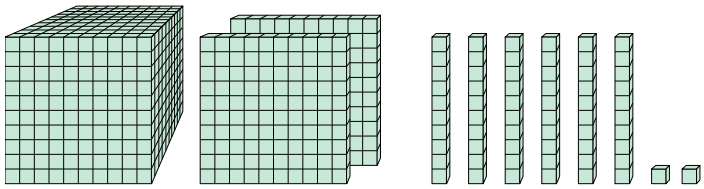

What digit is in the thousands place in the number above?

**5)**

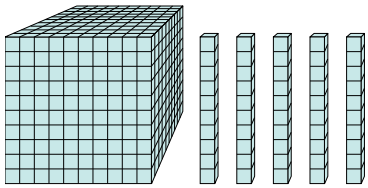

What digit is in the ones place in the number above?

**6)**

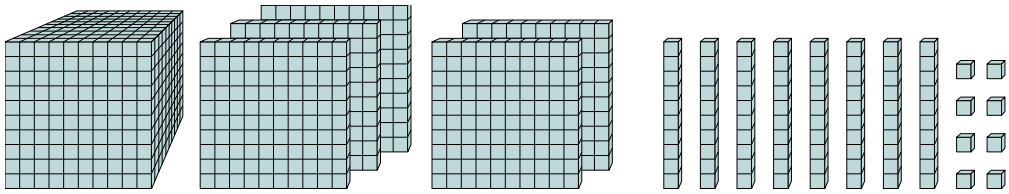

What digit is in the hundreds place in the number above?

**Answers**

1. 2
2. 5
3. 7
4. 1
5. 0
6. 5



| 1-6 | 83 | 67 | 50 | 33 | 17 | 0 |
|---|---|---|---|---|---|---|