Creating Clocks Name:

Draw the hour and minute hand on the clock so it represents the time shown.

1) 3:00

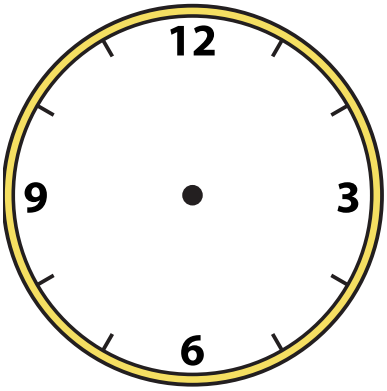

2)

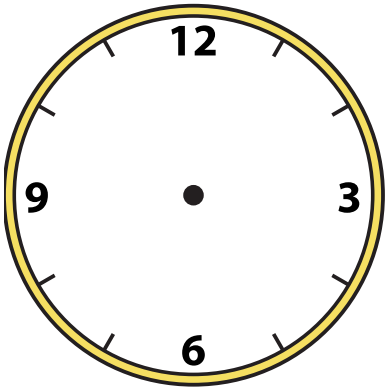

10:20

3) 5:55

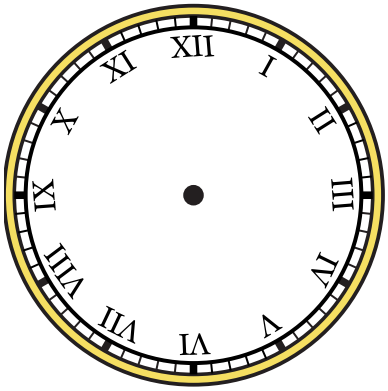

4) 7:50

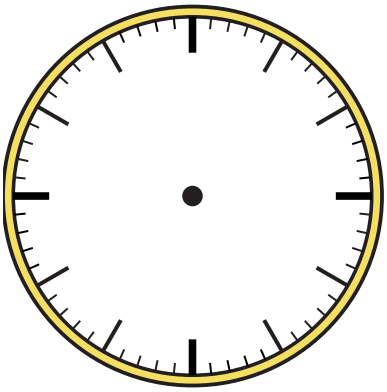

5)

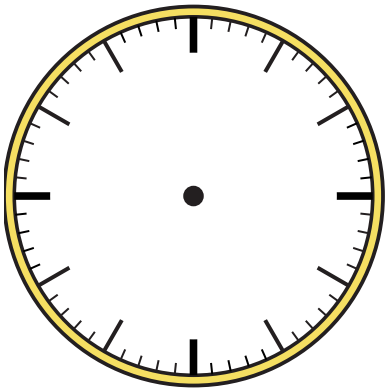

10:10

6) 2:25

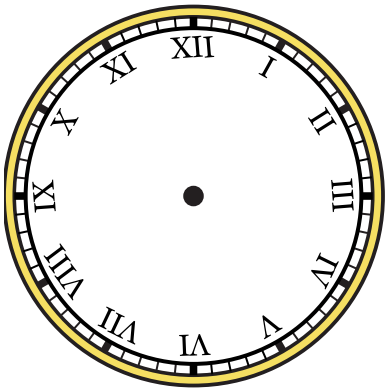

7) 7:00

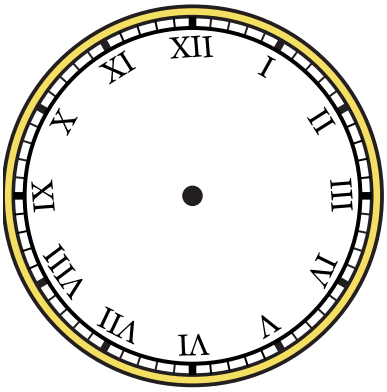

8) 9:25

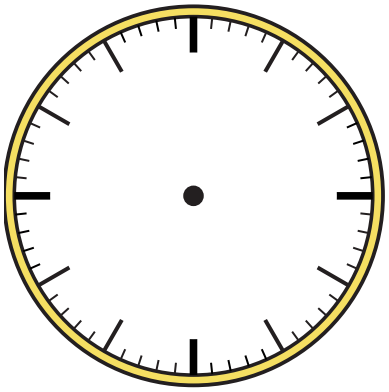

9) 1:10

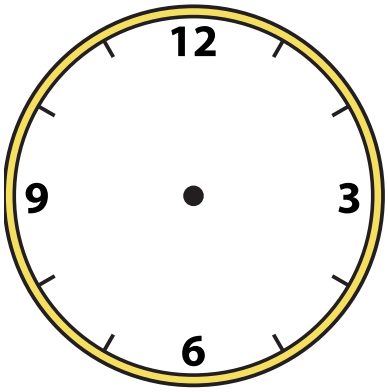

Creating Clocks Name: **Answer Key**

Draw the hour and minute hand on the clock so it represents the time shown.

1) 3:00

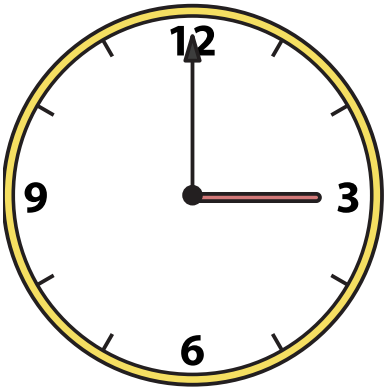

2)

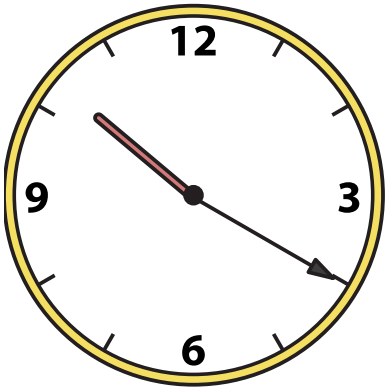

10:20

3) 5:55

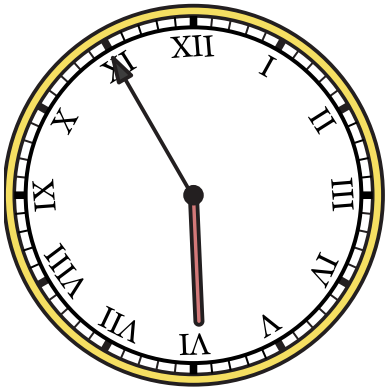

4) 7:50

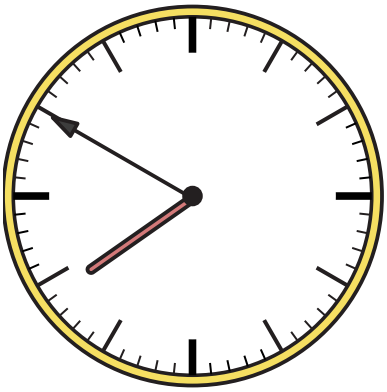

5)

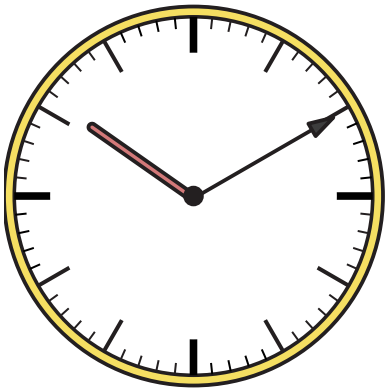

10:10

6) 2:25

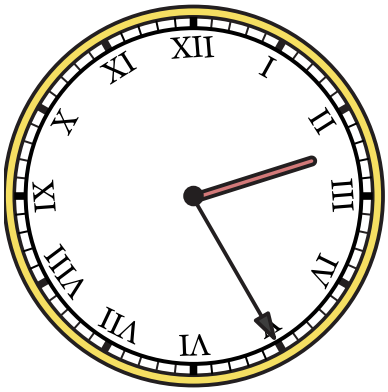

7) 7:00

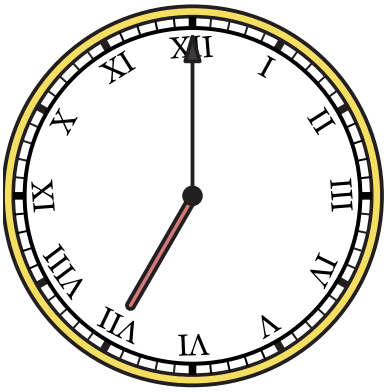

8) 9:25

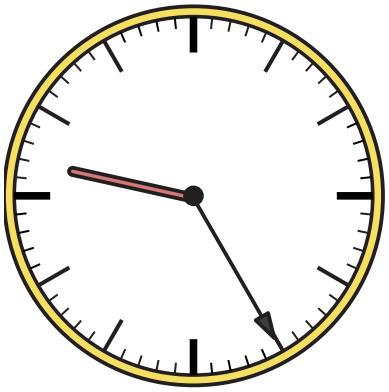

9) 1:10

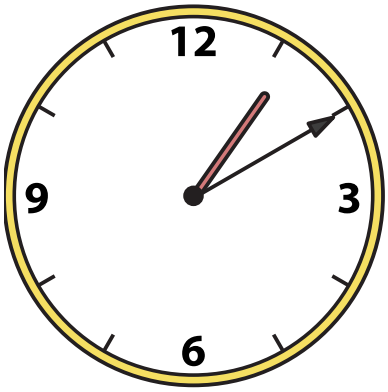