**Draw the hour and minute hand on the clock so it represents the time shown.**

**1)** 1:35

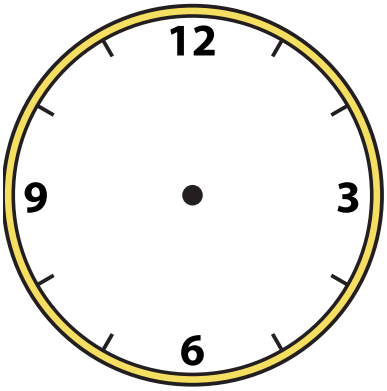


**2)** 8:20

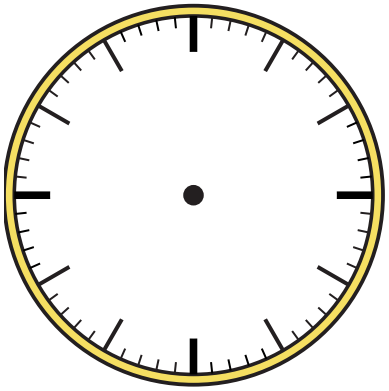

**3)** 1:10

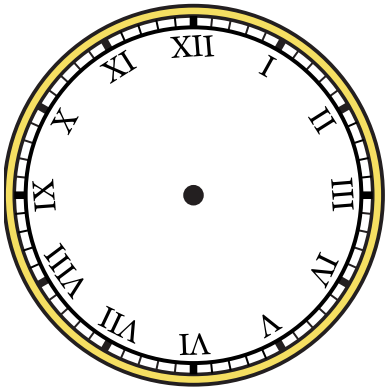


**4)**

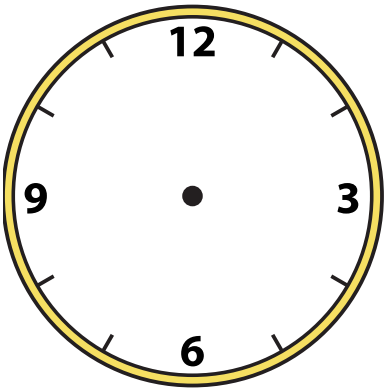

12:40

**5)** 4:15

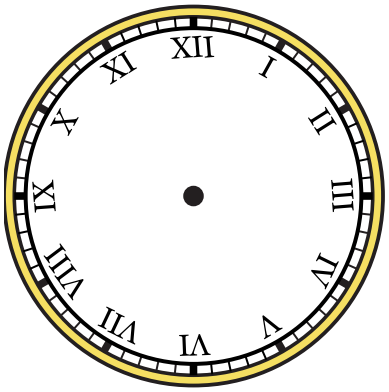


**6)**

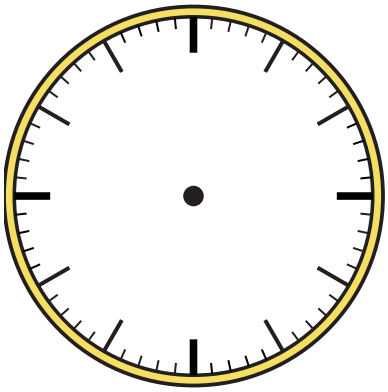

10:15

**7)** 6:55

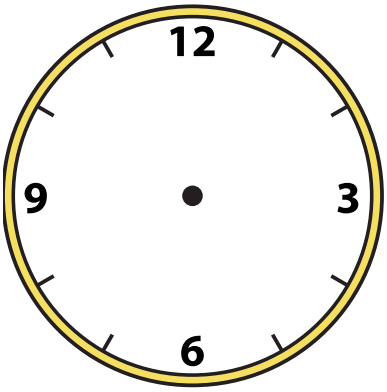


**8)** 2:55

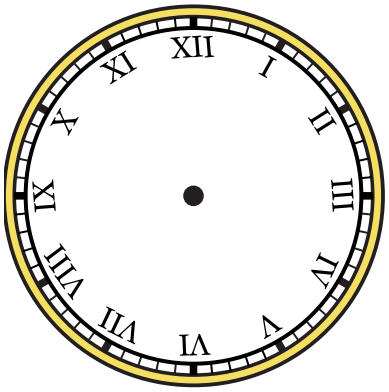


**9)** 4:25

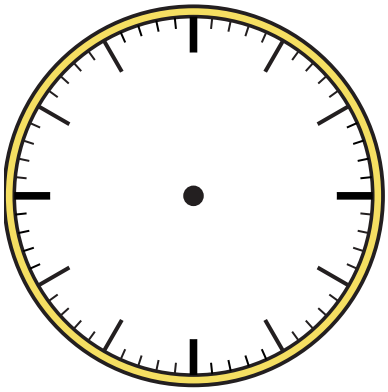



| 1-9 | 89 | 78 | 67 | 56 | 44 | 33 | 22 | 11 | 0 |
|---|---|---|---|---|---|---|---|---|---|

**Draw the hour and minute hand on the clock so it represents the time shown.**

**1)** 1:35

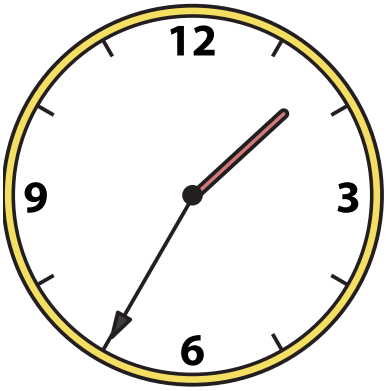


**2)** 8:20

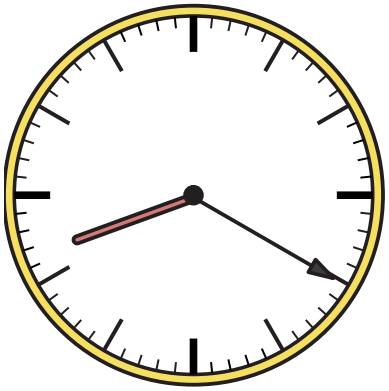

**3)** 1:10

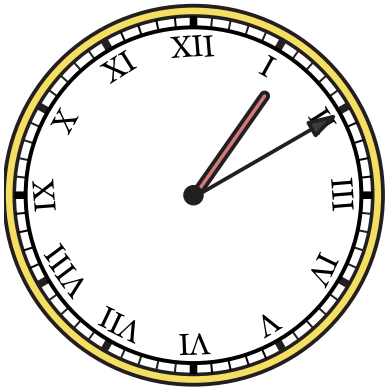


**4)**

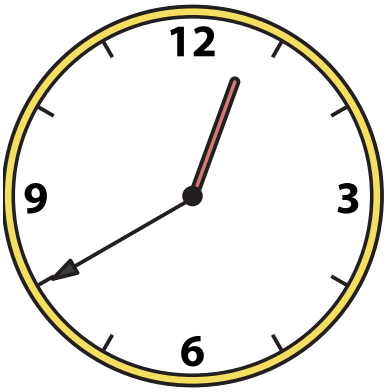

12:40

**5)** 4:15

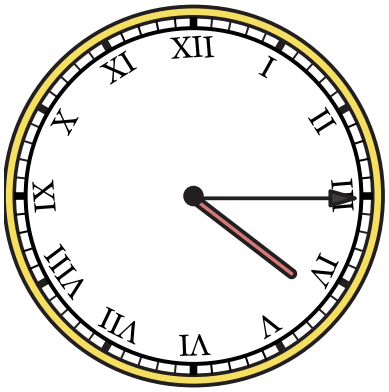


**6)**

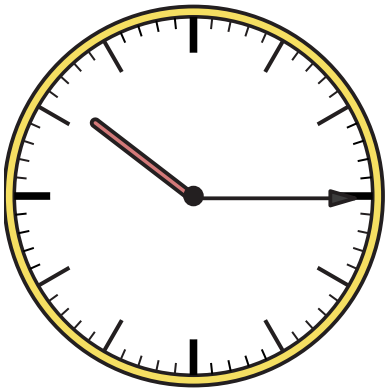

10:15

**7)** 6:55

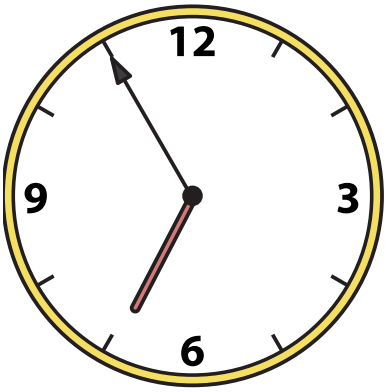


**8)** 2:55

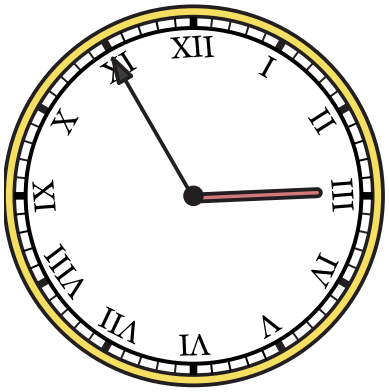


**9)** 4:25

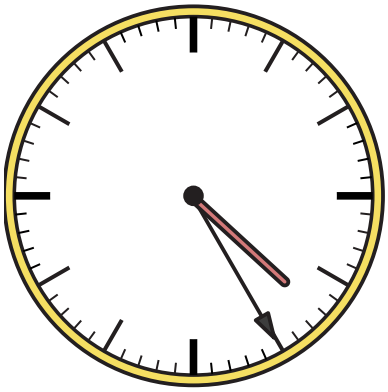



| 1-9 | 89 | 78 | 67 | 56 | 44 | 33 | 22 | 11 | 0 |
|---|---|---|---|---|---|---|---|---|---|