Creating Clocks Name:

**Draw the hour and minute hand on the clock so it represents the time shown.**

**1)** 2:11

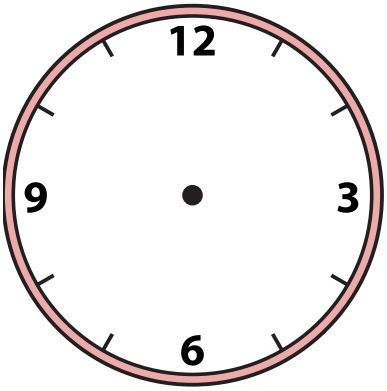


**2)** 3:29

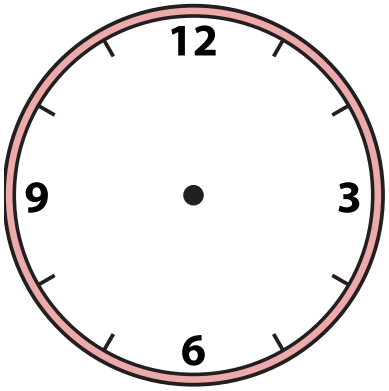


**3)** 3:18

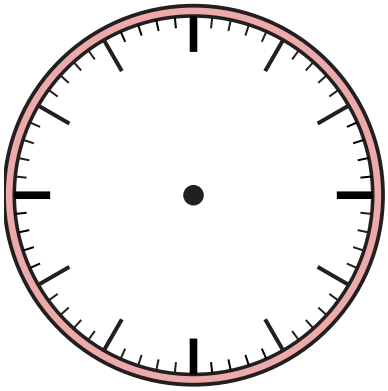

**4)** 6:05

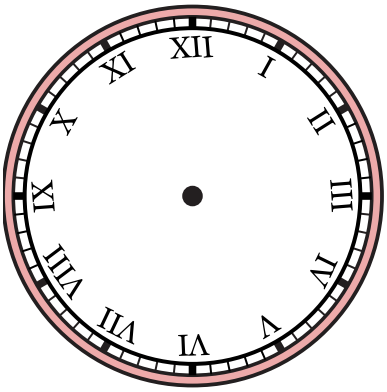


**5)** 2:30

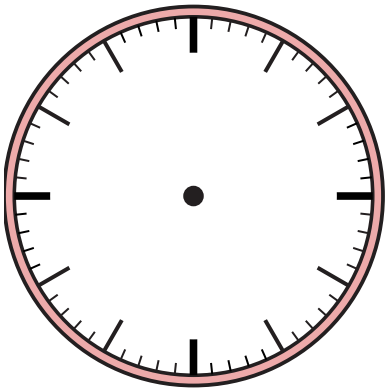

**6)**

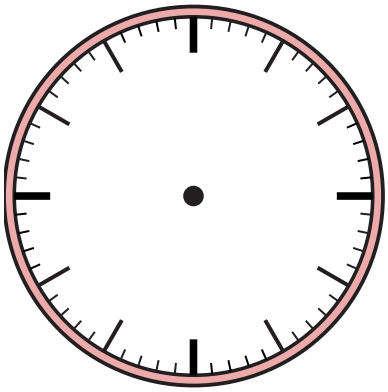

10:59

**7)** 8:10

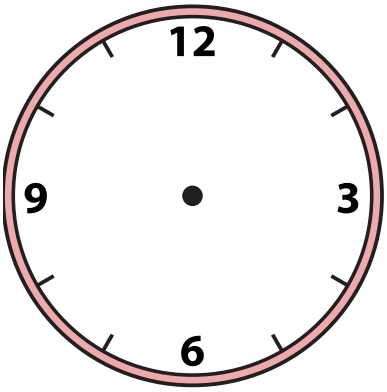


**8)** 2:46

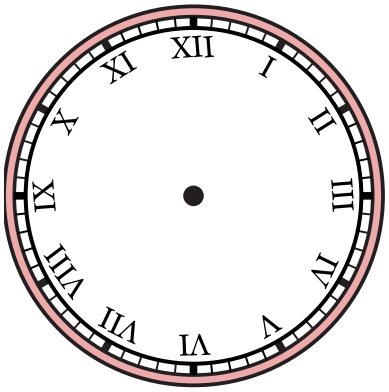


**9)** 1:49

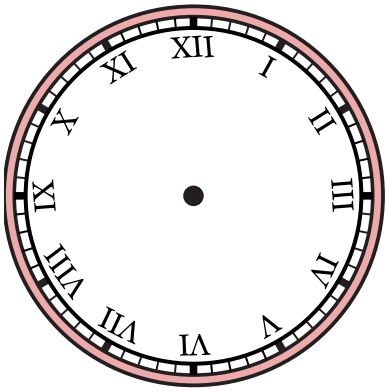

Creating Clocks Name: **Answer Key**

**Draw the hour and minute hand on the clock so it represents the time shown.**

**1)** 2:11

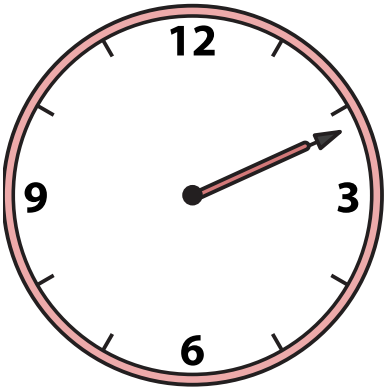


**2)** 3:29

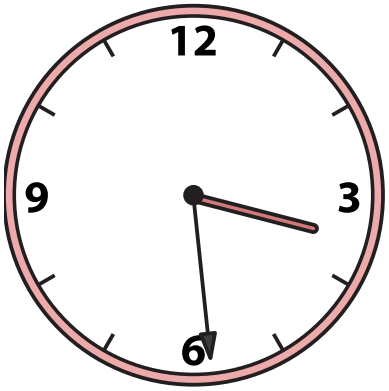


**3)** 3:18

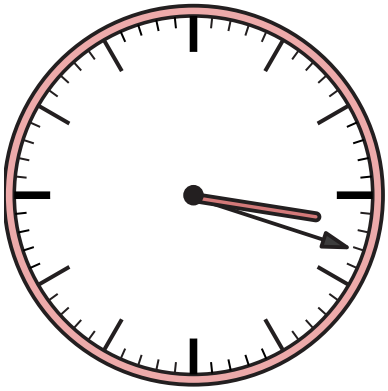

**4)** 6:05

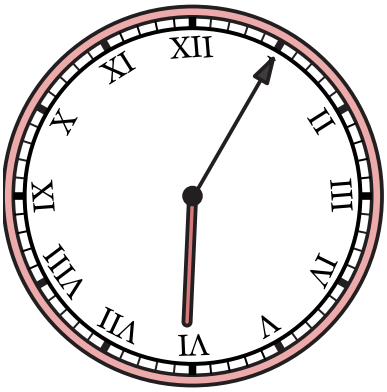


**5)** 2:30

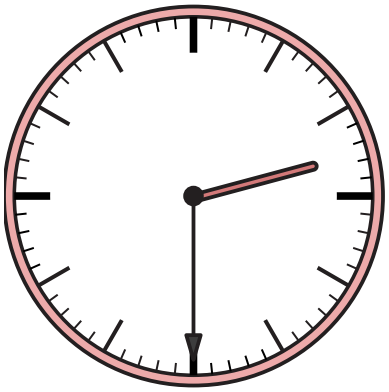

**6)**

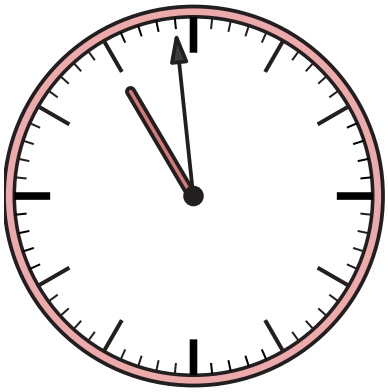

10:59

**7)** 8:10

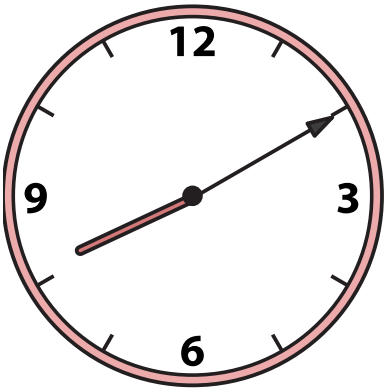


**8)** 2:46

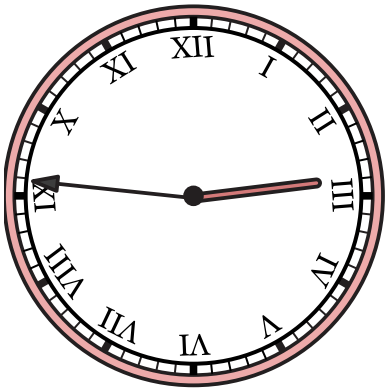


**9)** 1:49

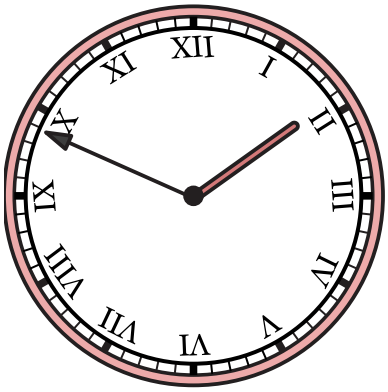