# Explaining X and Y with Proportionality

Name:

**Determine what the value of A means in each problem.**

**1)**

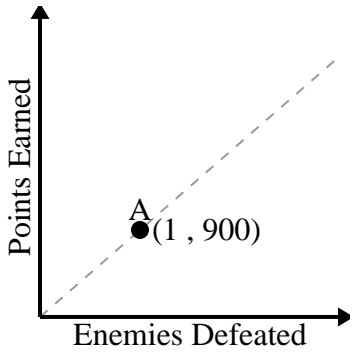


**2)**

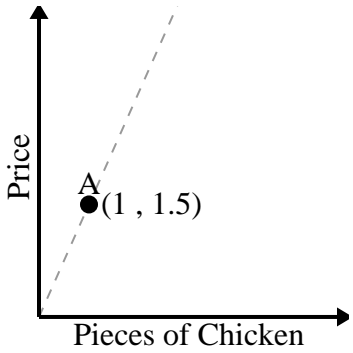


**3)**

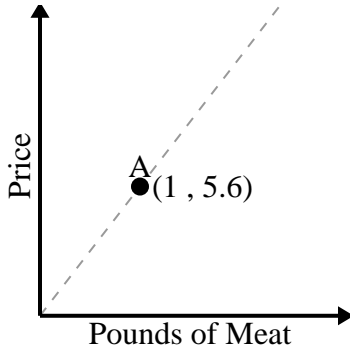


**4)**

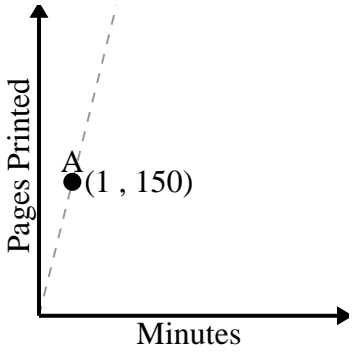


**5)**

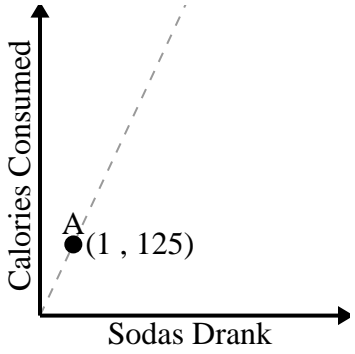


**6)**

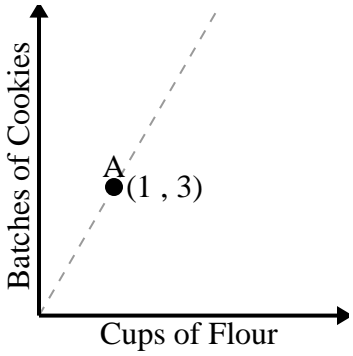

**Determine what the value of A means in each problem.**

**1)**

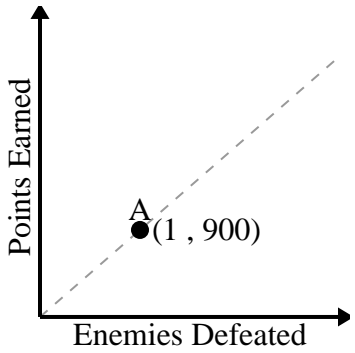


For every enemy defeated 900 points are earned.

**2)**

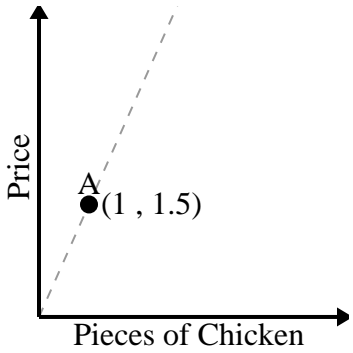


Every piece of chicken costs $1.5.

**3)**

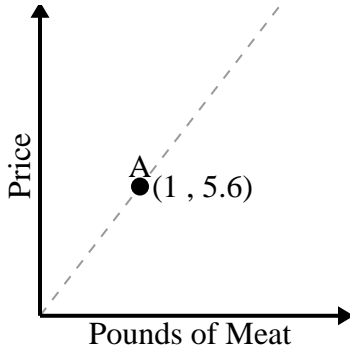


Every pound of meat costs $5.6.

**4)**

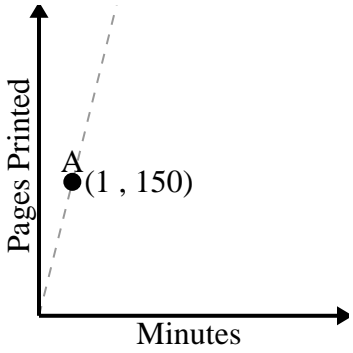


Every minute 150 pages are printed.

**5)**

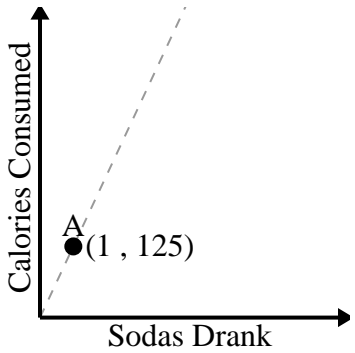


For every soda drank 125 calories are consumed.

**6)**

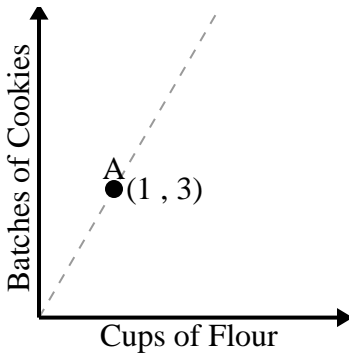


For every cup of flour 3 batches of cookies can be made.