Reading a Pie Graph

Name:

Use the graph to solve.

Class Election Results

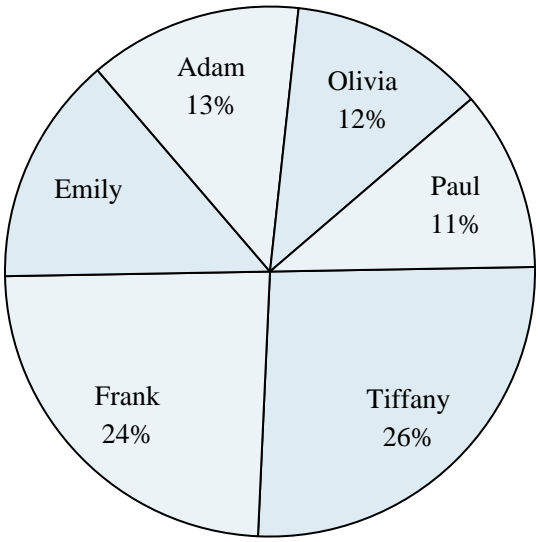

1) What percent of people voted for Olivia?

2) Who got the least number of votes?

3) What percent of people voted for either Adam or Tiffany?

4) Who won the election?

5) Which two candidates had about half the votes?

Favorite Pizza Topping

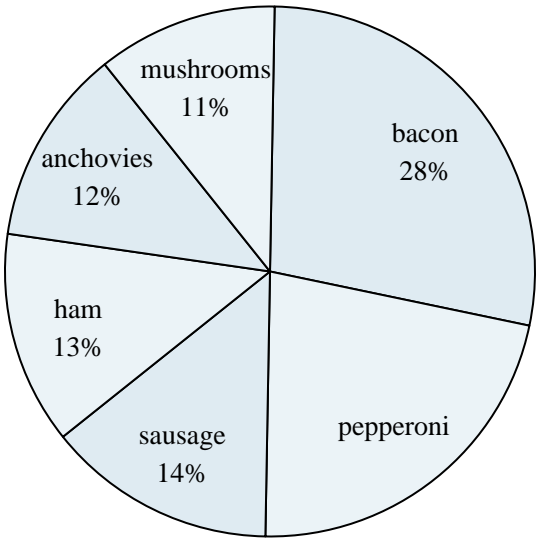

6) Which topping was the most popular?

7) Which topping was the least popular?

8) What percent of people said sausage was their favorite?

9) What percent of people said either ham or mushrooms was their favorite?

10) Which two toppings did about half the people like the best?

Answers

1. _____
2. _____
3. _____
4. _____
5. _____
6. _____
7. _____
8. _____
9. _____
10. _____

Reading a Pie Graph

Name: **Answer Key**

Use the graph to solve.

Class Election Results

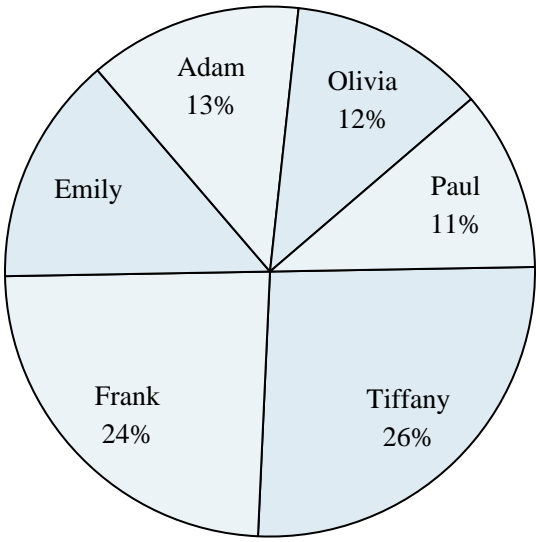

1) What percent of people voted for Olivia?

2) Who got the least number of votes?

3) What percent of people voted for either Adam or Tiffany?

4) Who won the election?

5) Which two candidates had about half the votes?

Favorite Pizza Topping

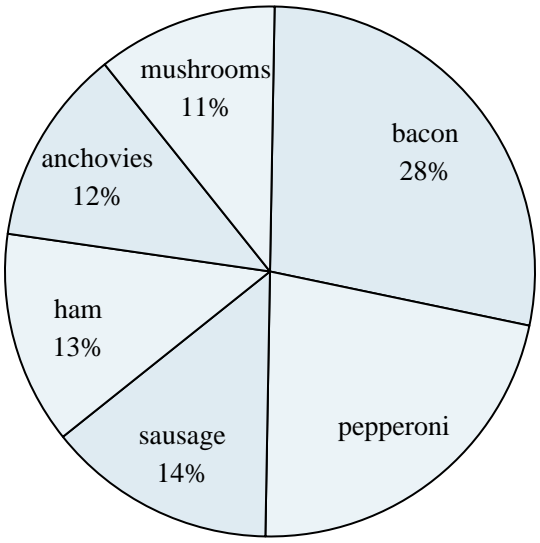

6) Which topping was the most popular?

7) Which topping was the least popular?

8) What percent of people said sausage was their favorite?

9) What percent of people said either ham or mushrooms was their favorite?

10) Which two toppings did about half the people like the best?

Answers

1. **12%**
2. **Paul**
3. **39%**
4. **Tiffany**
5. **Tiffany & Frank**
6. **bacon**
7. **mushrooms**
8. **14%**
9. **24%**
10. **bacon & pepperoni**

1-10	90	80	70	60	50	40	30	20	10	0