# Rewriting Multiplication Problems

Name:

**Express each set as a multiplication problem.**

Ex)

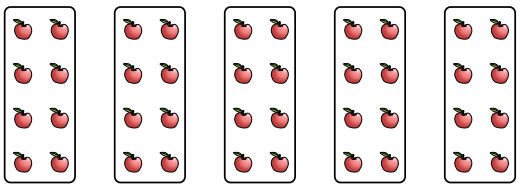

1)

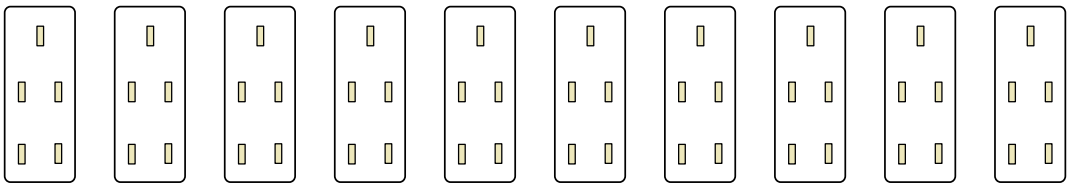

2)

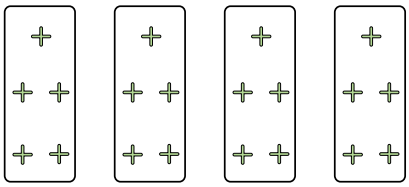

3)

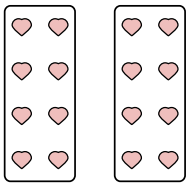

4)

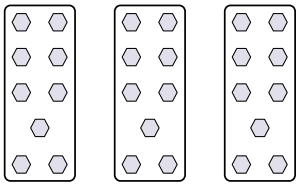

5)

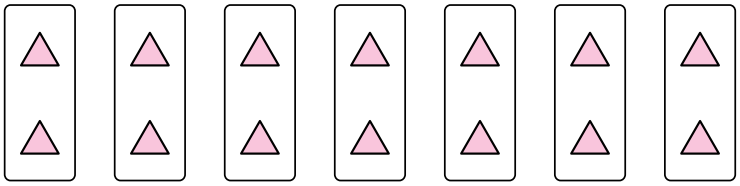

6)

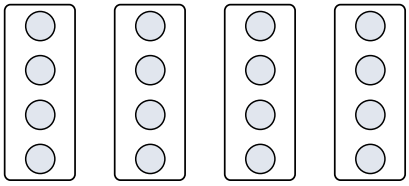

7)

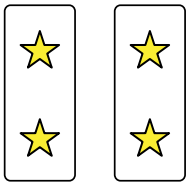

8)

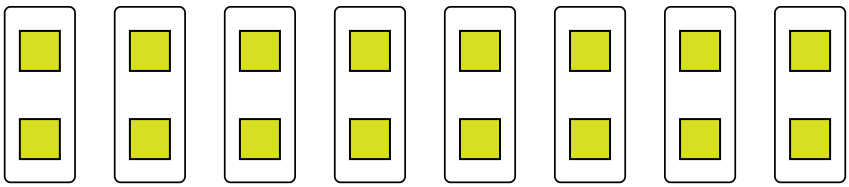

## Answers

Ex. 5×8=40

1. _____

2. _____

3. _____

4. _____

5. _____

6. _____

7. _____

8. _____



| 1-8 | 88 | 75 | 63 | 50 | 38 | 25 | 13 | 0 |
|---|---|---|---|---|---|---|---|---|

Rewriting Multiplication Problems

Name: **Answer Key**

**Express each set as a multiplication problem.**

**Ex)**

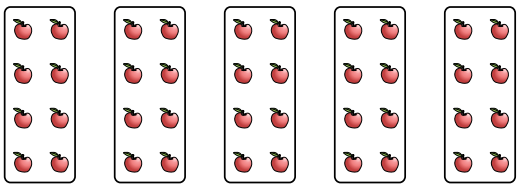

**1)**

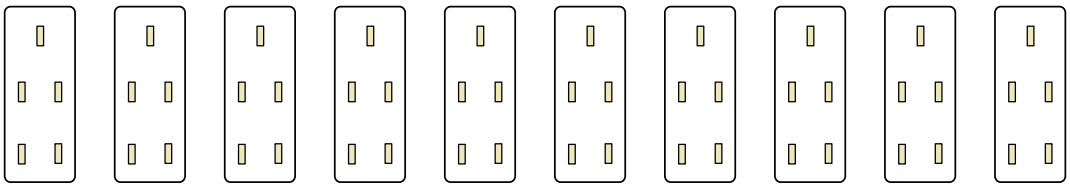

**2)**

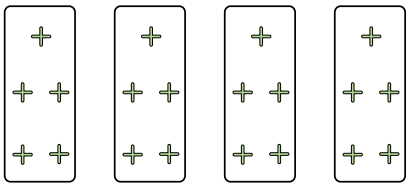

**3)**

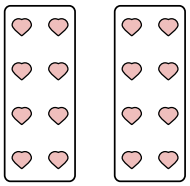

**4)**

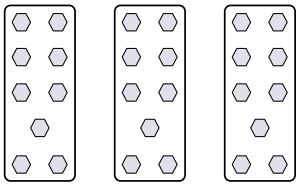

**5)**

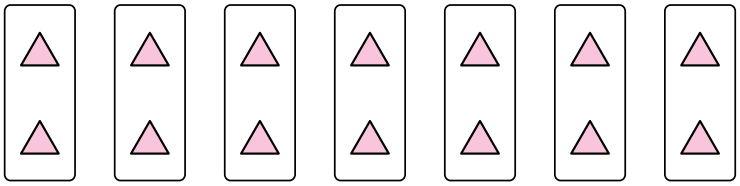

**6)**

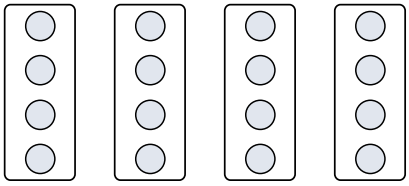

**7)**

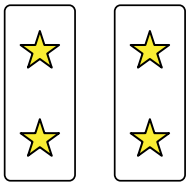

**8)**

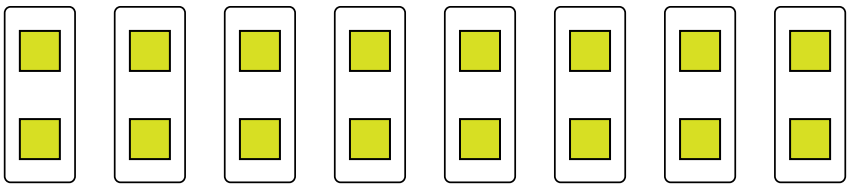

## Answers

Ex. 5×8=40

1. 10×5=50
2. 4×5=20
3. 2×8=16
4. 3×9=27
5. 7×2=14
6. 4×4=16
7. 2×2=4
8. 8×2=16



| 1-8 | 88 | 75 | 63 | 50 | 38 | 25 | 13 | 0 |
|---|---|---|---|---|---|---|---|---|