Naming Fractions

Name:

Determine which letter best describes the shaded portion.

1)

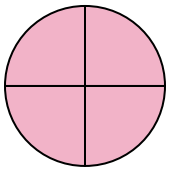

A. one-half
B. four-quarters
C. two-quarters

2)

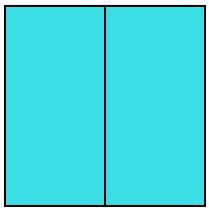

A. one-half
B. two-quarters
C. two-halves

3)

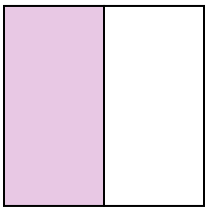

A. two-halves
B. one-half
C. three-fourths

4)

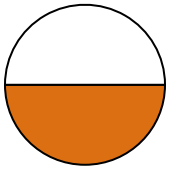

A. two-quarters
B. one-half
C. one-quarter

5)

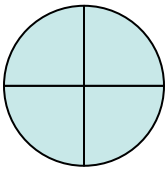

A. two-fourths
B. one-fourth
C. four-fourths

6)

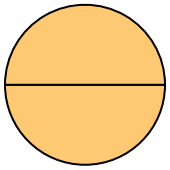

A. two-halves
B. four-fourths
C. one-quarter

7)

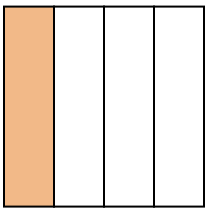

A. two-halves
B. one-quarter
C. one-half

8)

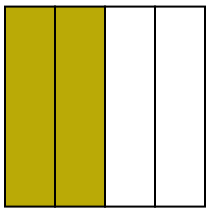

A. two-quarters
B. four-fourths
C. one-quarter

9)

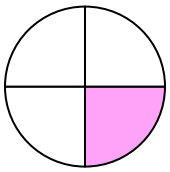

A. four-fourths
B. one-fourth
C. one-half

Answers

1. _____
2. _____
3. _____
4. _____
5. _____
6. _____
7. _____
8. _____
9. _____

1-9	89	78	67	56	44	33	22	11	0

Naming Fractions

Name: **Answer Key**

Determine which letter best describes the shaded portion.

1)

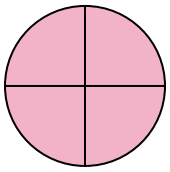

A. one-half
B. four-quarters
C. two-quarters

2)

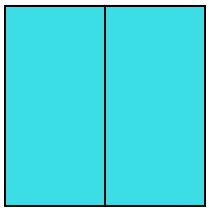

A. one-half
B. two-quarters
C. two-halves

3)

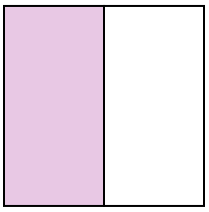

A. two-halves
B. one-half
C. three-fourths

4)

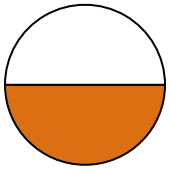

A. two-quarters
B. one-half
C. one-quarter

5)

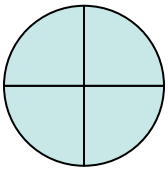

A. two-fourths
B. one-fourth
C. four-fourths

6)

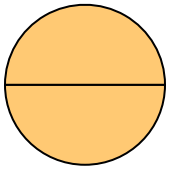

A. two-halves
B. four-fourths
C. one-quarter

7)

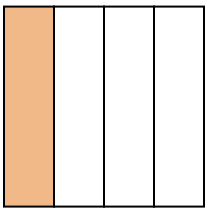

A. two-halves
B. one-quarter
C. one-half

8)

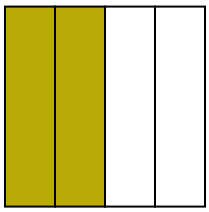

A. two-quarters
B. four-fourths
C. one-quarter

9)

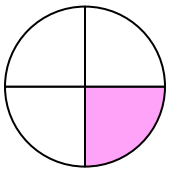

A. four-fourths
B. one-fourth
C. one-half

Answers

1. B
2. C
3. B
4. B
5. C
6. A
7. B
8. A
9. B